Week 2

Plattsburg Public School
Learning from Home

Purple Numeracy
Kamilaroi

Dear parents,

If any task is proving difficult your child may leave it and move on. There is no need to cause frustration in the house.

Hopefully see you all soon.

Mr H

Friday

How did you get there - Number Sentence

Code

PLUS 10

TAKE ONE

24

PLUS ONE

Written as Words

Skip count on by 2's

TAKE 10

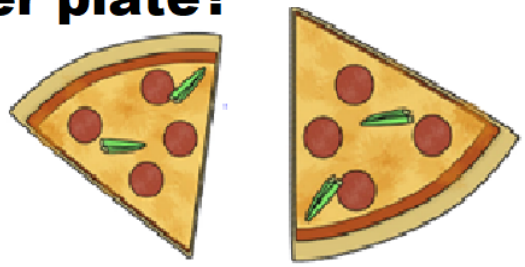

Miss Bianchi has won her class a free pizza lunch. She eats 7 slices of pizza and has 2 more slices left on her plate. How many slices of pizza did she first have on her plate?

5 + 3= ☐

7 - 4= ☐

11 - 3= ☐

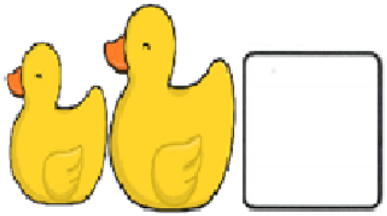

You have 11 rubber ducks to play with, Mum buys you 2 more. How many do you have now?

Laicy wants to find 10 flowers. She has already picked up 5. How many more does she need?

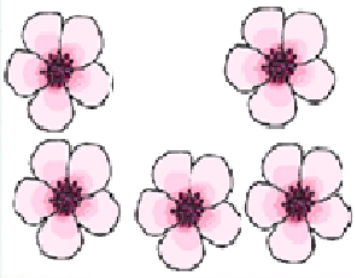

Add up all the coins. How much money is there? =_____ cents.

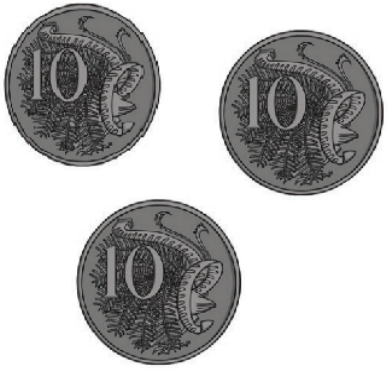

Complete the following sequences:

a) **2, 4, ___, 8, ___, 12 ___, 16.**

b) **20, 18, 16, ___, ___, 10 ___.**

c) **10, 20, 30, ___, 50, ___, ___.**

d) **5, 10, ___, 20, ___, ___, 35.**

Addition Facts to 10

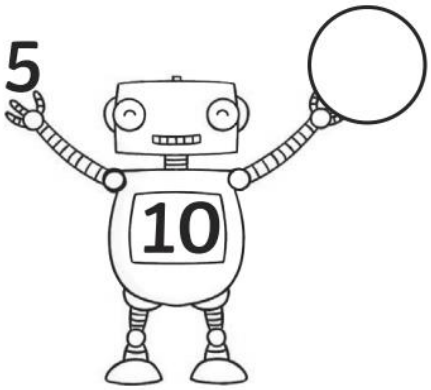

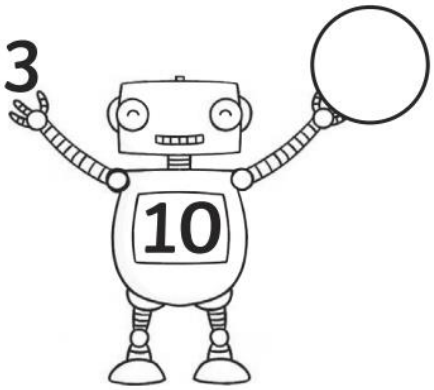

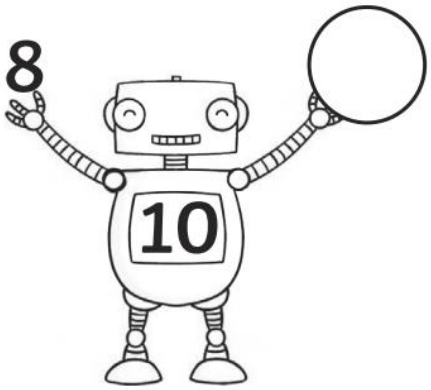

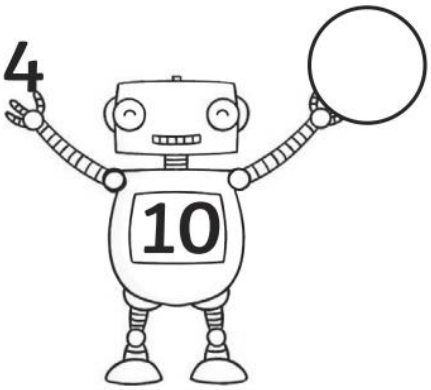

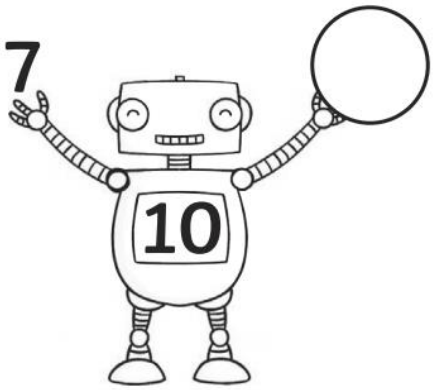

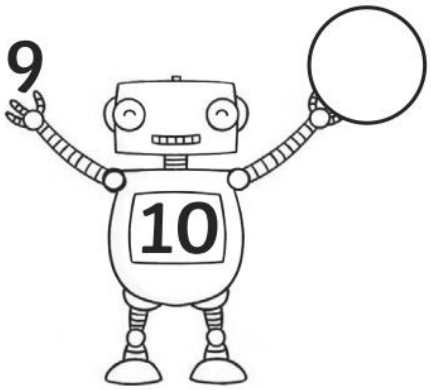

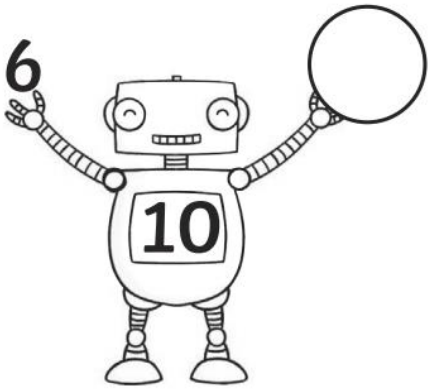

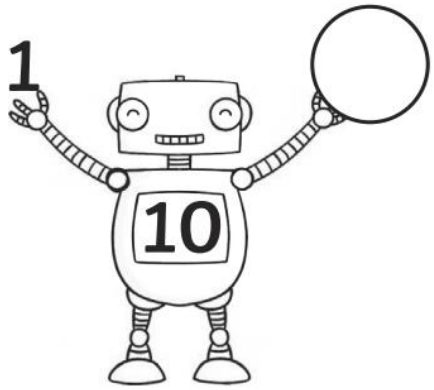

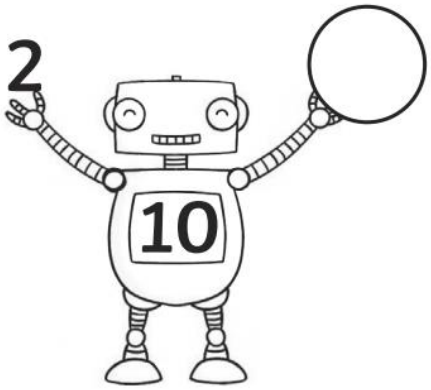

Can you find the missing addition fact to make 10 in the robot's tummy?

Gingerbread man

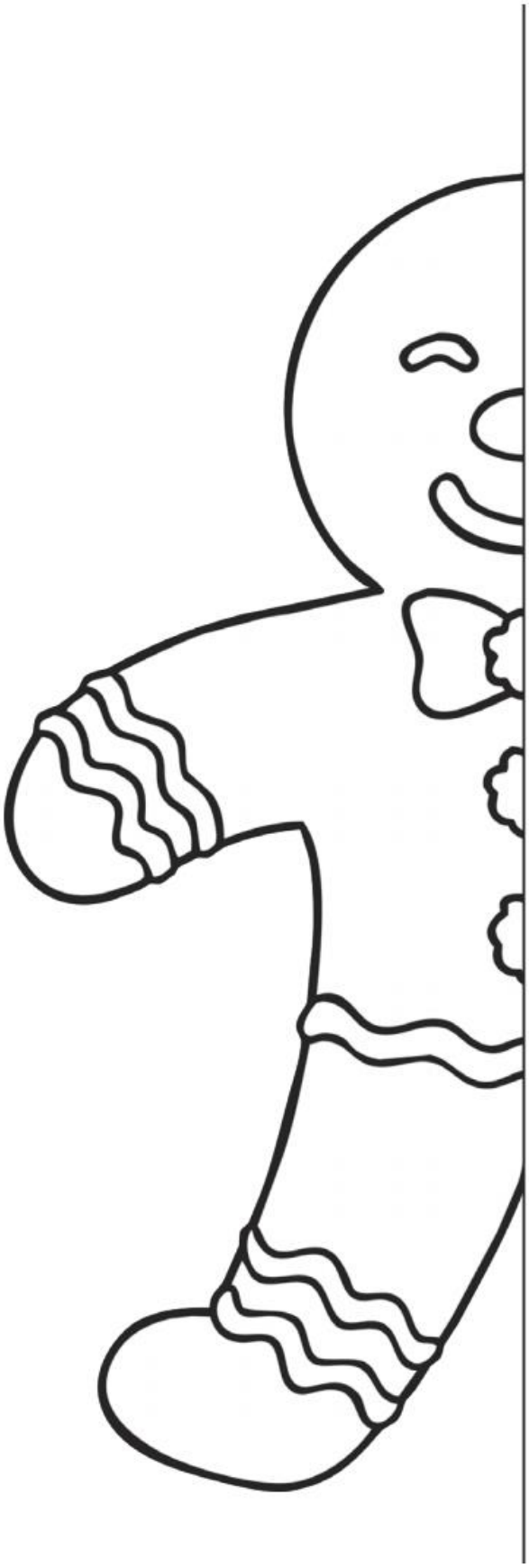

Monday

How did you get there - Number Sentence

Code

PLUS 10

TAKE ONE

58

PLUS ONE

TAKE 10

Written as Words

Skip count on by 2's

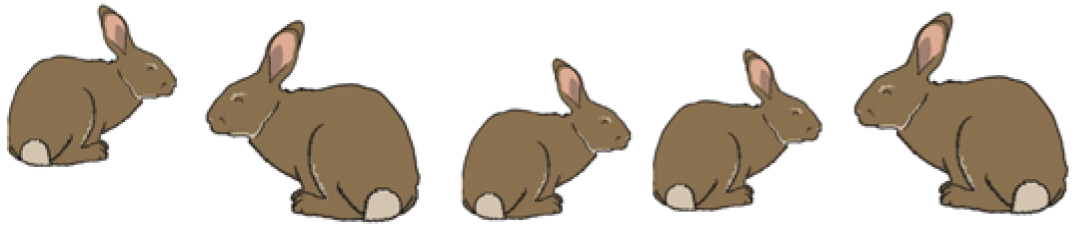

Max spots 11 rabbits in the park. He sees that 6 run away. How many rabbits are there left?

_____ rabbits.

6 + 4 = ☐

8 + 3 = ☐

7 + 4 = ☐

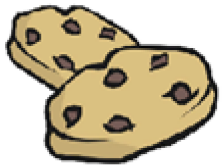

You give 2 cookies to Ava, 2 cookies to Sam and 4 cookies to the teacher. How many cookies did you give away?

You have 15 balls in your bag. Your friend gives you 5 more. How many balls do you have in total?

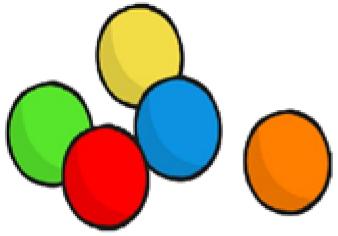

Count how much money you have.

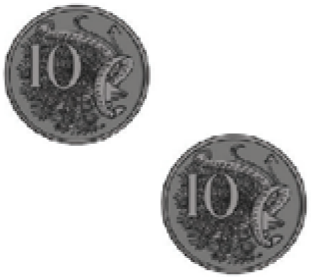

I have ☐ cents.

Complete the following sequences:

a) **4, ____, 6, 7, ____, 9, ____, 11.**

b) **6, 8, ____, 12, ____, 16, ____, 20.**

c) **16, 14, ____, 10, 8, ____, ____, 2.**

d) **22, ____, 26, 28, ____, ____, 34.**

2D Shape Repeating Patterns

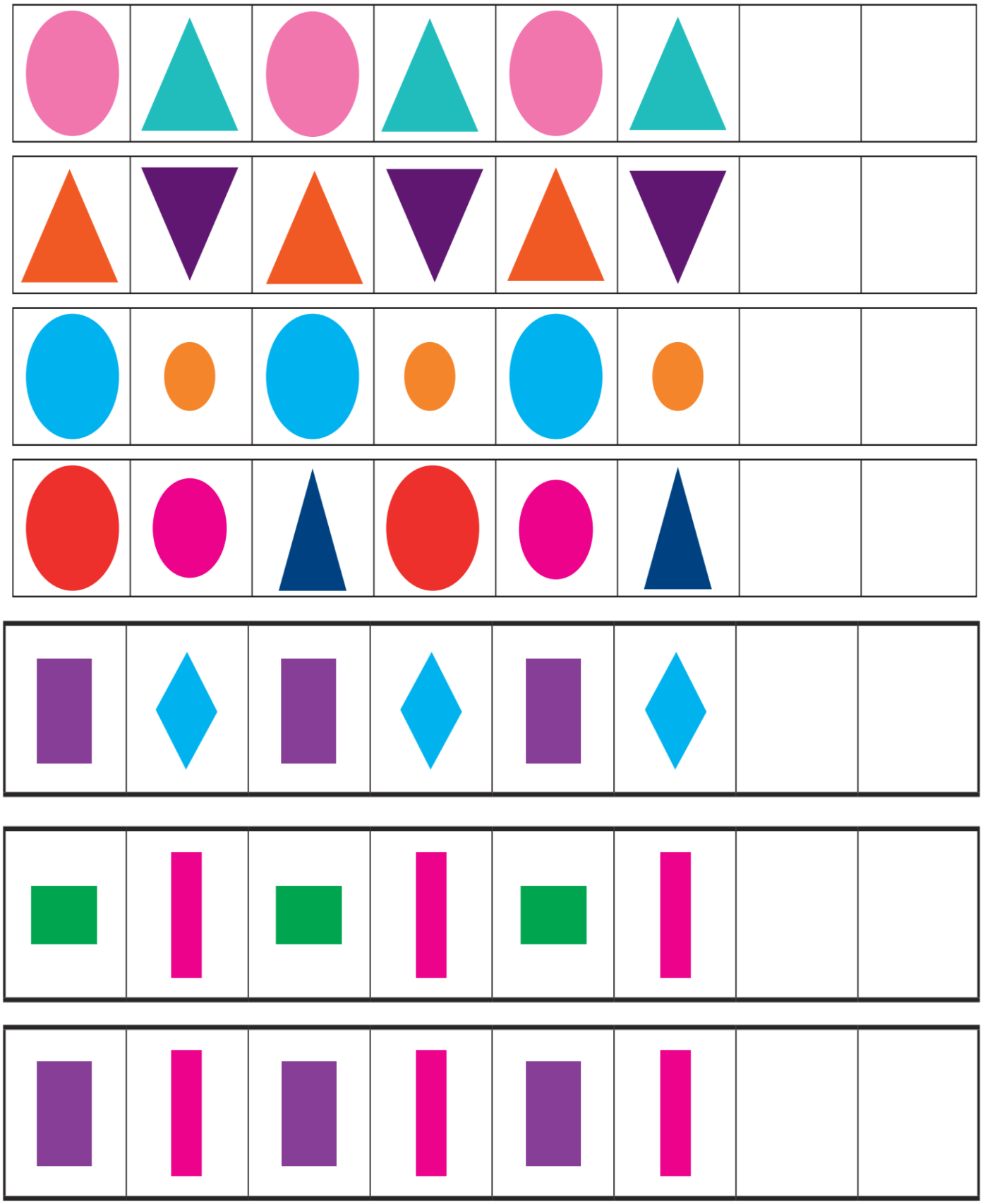

Can you complete the patterns? What shapes can you see?

Fill in the Missing Numbers

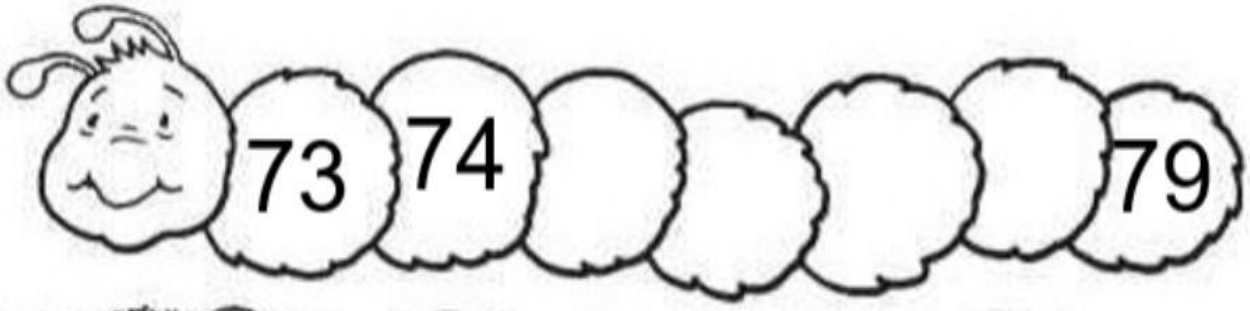

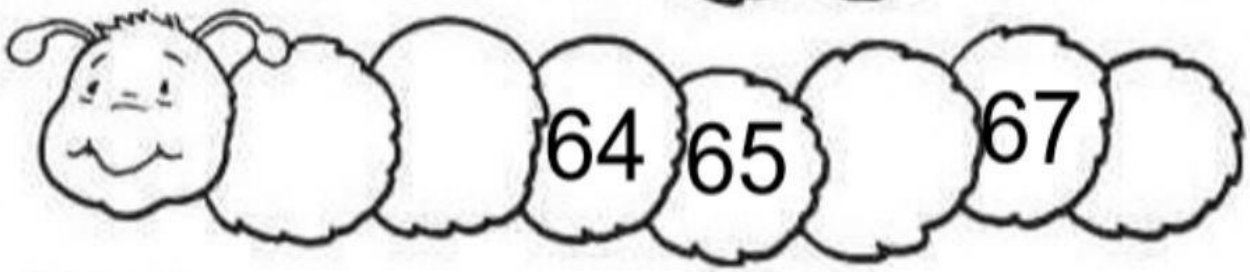

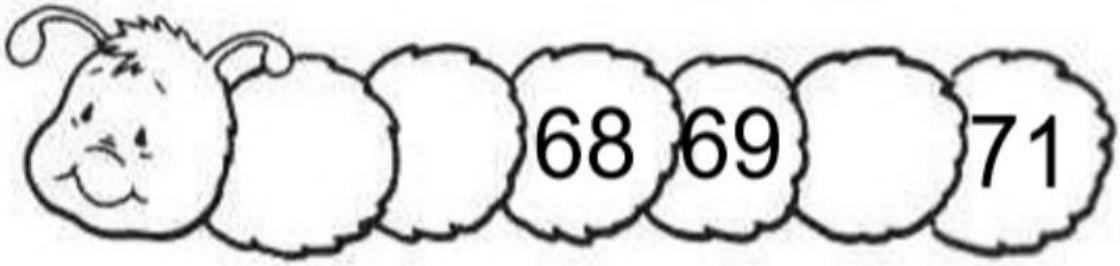

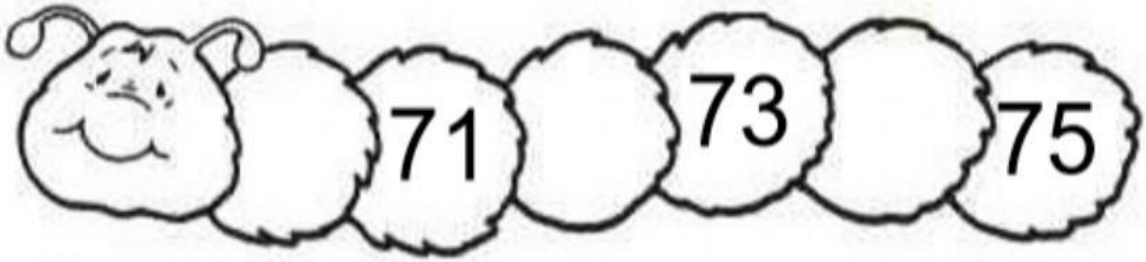

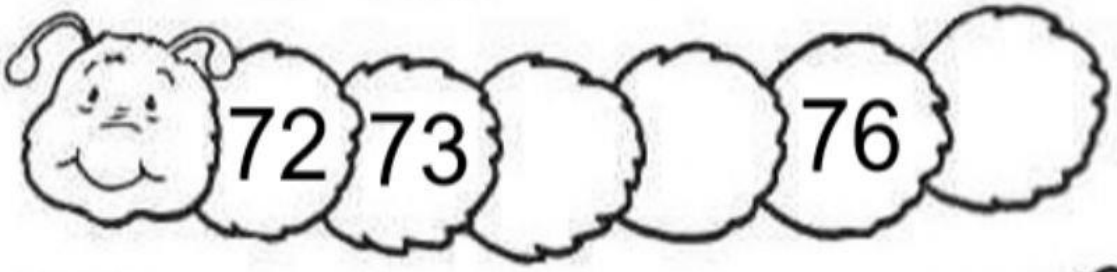

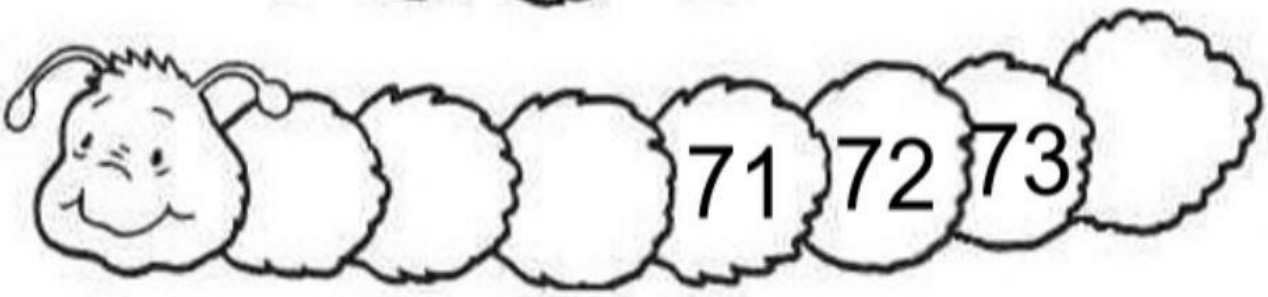

Tuesday

How did you get there - Number Sentence

Code

PLUS 10

TAKE ONE

18

PLUS ONE

Written as Words

Skip count on by 2's

TAKE 10

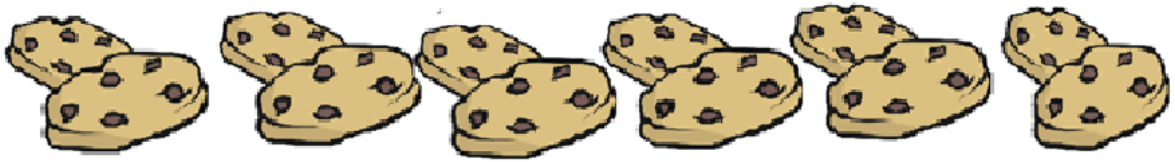

The teacher has six boys in her class. She gives each boy 2 cookies. How many cookies did she give away?

_____ cookies

15 - 4 = ☐

17 - 5 = ☐

19 - 6 = ☐

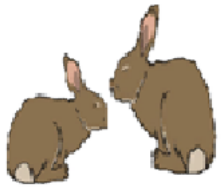

Peter has 21 rabbits in his house and 2 run away. How many rabbits are left?

☐

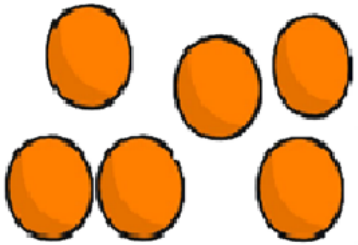

Mum buys 12 oranges, when she gets home there is only 6 left, how many oranges did she lose?

☐

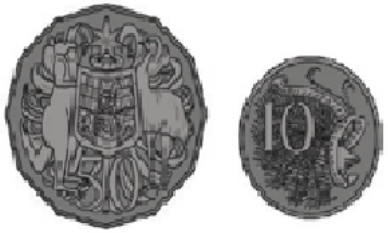

Count how much money you have.

I have ☐ cents.

Complete the following sequences:

a) 13, 15, ____, 19, ____, 23.

b) 16, 14, 12, ____, 8, ____.

c) 5, 10, ____, ____, 25, ____.

d) 35, 30, ____, 20, ____, 10.

One More, One Less
Number Writing Sheet

Write the numbers that come before and after.

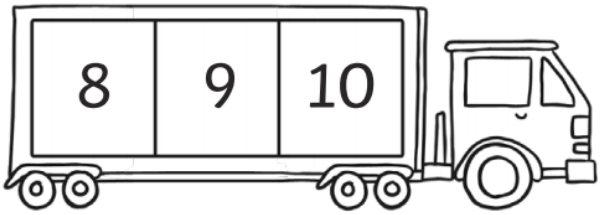

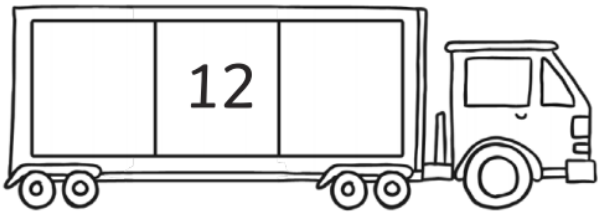

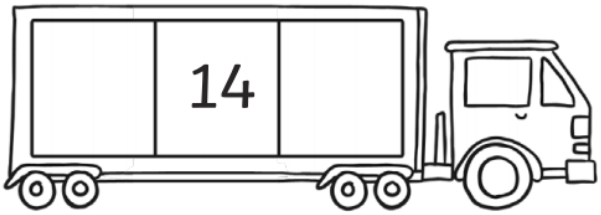

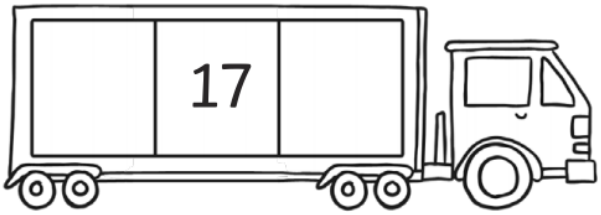

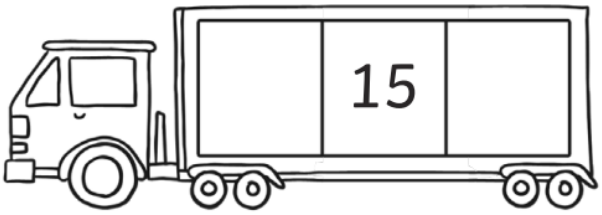

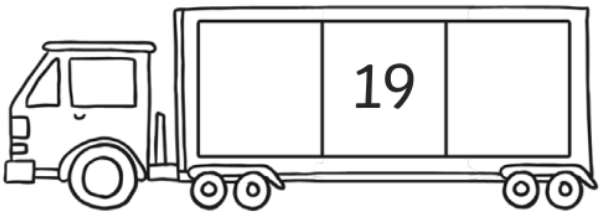

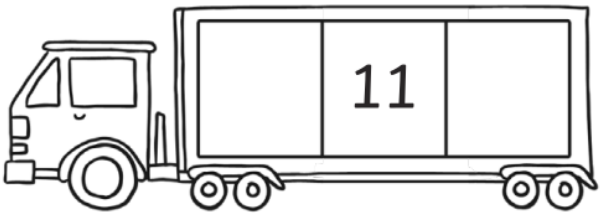

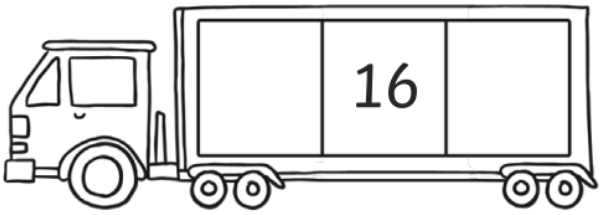

Addition Facts to 20

Use known number facts to fill in the missing numbers **- friends of 20**

1.

20	
	4

2.

20	
10	

3.

20	
2	

4.

20	
	6

5.

20	
12	

6.

20	
	10

7.

20	
	14

8.

20	
18	

9.

20	
	16

10.

20	
8	

Wednesday

How did you get there - Number Sentence

Code

PLUS 10

TAKE ONE

72

PLUS ONE

Written as Words

Skip count on by 2's

TAKE 10

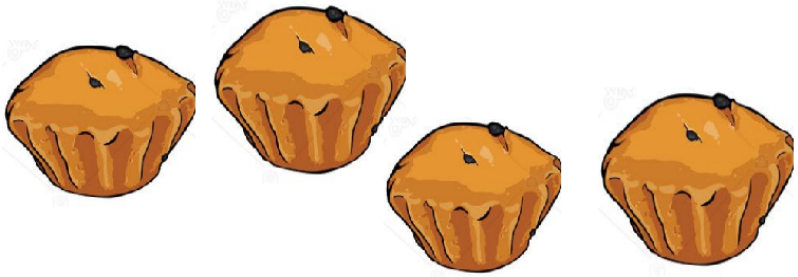

On your birthday, you are going to give all the kids in Year 1 and 2 a muffin. If there is 8 kids in year one and 7 kids in year two, how many muffins will you give out?

_____ muffins

7 + 5 = ☐

9 + 4 = ☐

13 - 5 = ☐

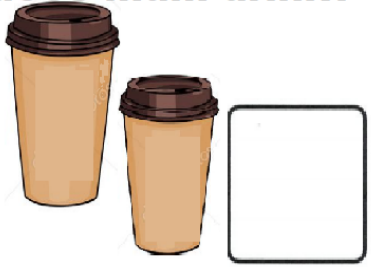

Mum drinks twice as many hot drinks as you. If you drink 2 cups, how many cups does mum drink?

Your family use 3 sauce bottles every week. How many bottles will you use in 3 weeks?

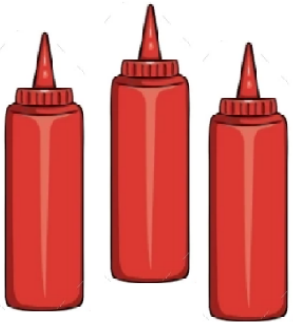

Count how much money you have.

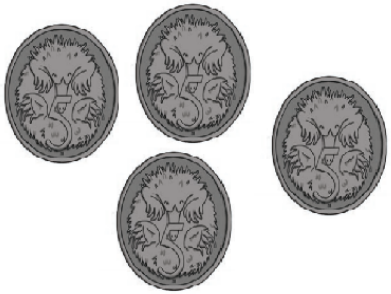

I have ☐ cents.

Complete the following sequences:

a) 25, 30, ____, 40, ____, 50, ____, 60.

b) 40, 35, ____, ____, 20, 15, ____, 5.

c) 20, 30, ____, 50, ____, ____, 80.

d) 70, ____, 50, 40, 30, ____, ____.

Addition and Subtraction Fact Families to 20

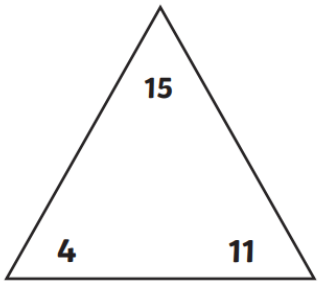

Fill in each box using the numbers in the triangles.

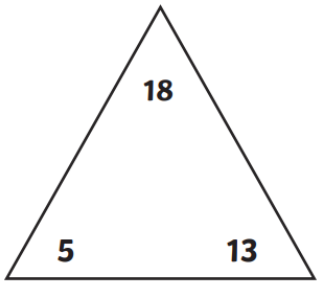

4	+	11	=	15
11	+		=	
15	-	11	=	4
15	-		=	

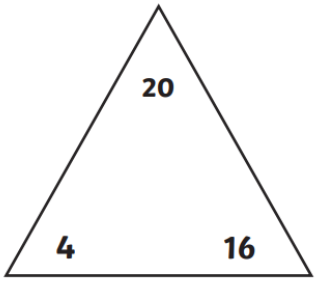

	+		=	
	+		=	
	-		=	
	-		=	

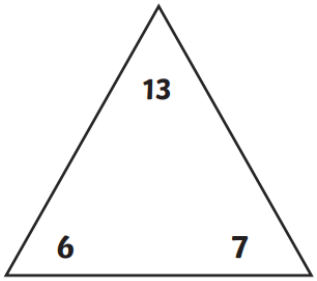

	+		=	
	+		=	
	-		=	
	-		=	

	+		=	
	+		=	
	-		=	
	-		=	

Can you fill in the missing numbers?

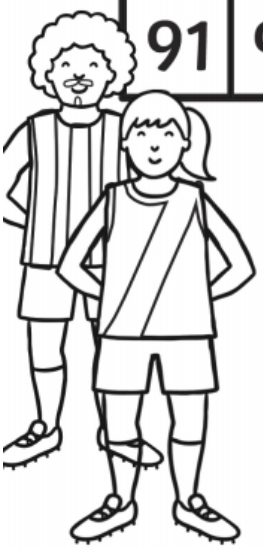

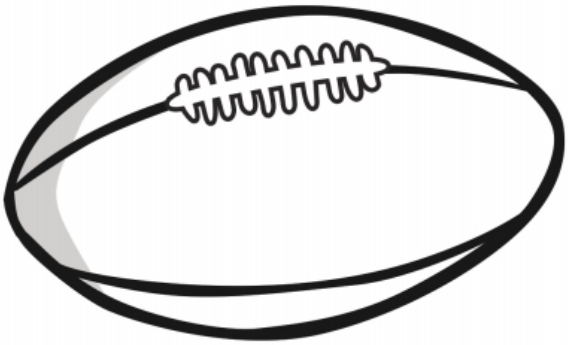

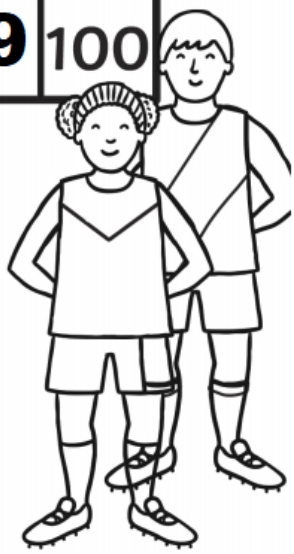

1		3	4		6		8	9	10
11	12		14		16	17		19	20
21		23		25	26		28		30
31		33	34	35			38	39	
41	42	43			46		48		50
51		53	54			57	58	59	60
61	62	**63**	64	65	66	67	68	**69**	70
71	72	73	74	**75**	76	**77**	78	79	80
81	82	**83**	84	85	86	87	88	89	90
91	92	93	94	95	**96**	97	98	**99**	100

Thursday

How did you get there - Number Sentence

Code

PLUS 10

TAKE ONE

64

PLUS ONE

Written as Words

Skip count on by 2's

TAKE 10

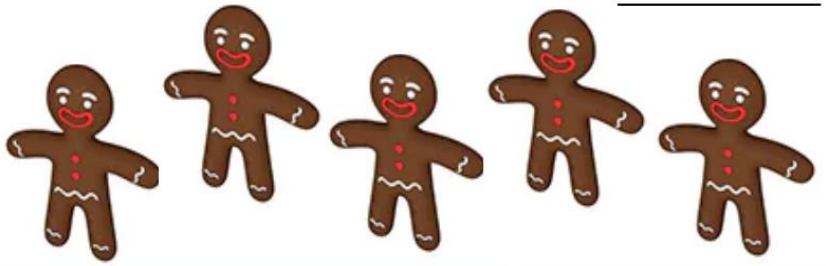

You are baking gingerbread cookies with Mum and your friend. Each of you want 5 cookies each. How many cookies will you bake in total?

_____ **cookies**

13 + 5 = ☐

18 - 4 = ☐

8 + 3 = ☐

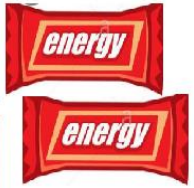

If you ate 17 bars on Monday and 8 bars on Tuesday, how many did you eat in total?

☐

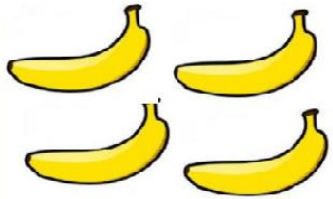

There are 4 bananas in a bag. How many bananas would there be in 2 bags?

☐

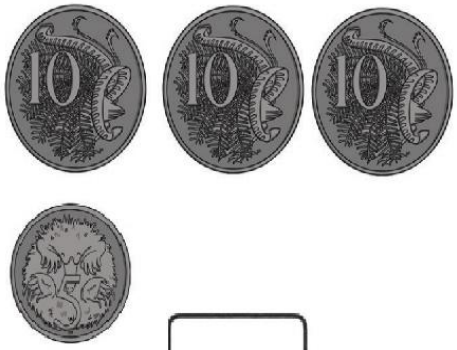

Count how much money you have.

I have ☐ **cents.**

Complete the following sequences:

a) **22, 24, _____, 28, _____, 32, _____, 36.**

b) **45, 50, 55, _____, _____, 70, _____, 80.**

c) **30, 40, 50, _____, 70, _____, _____, 100.**

d) **38, 36, _____, 32, _____, 28, _____, 24.**

Crunch and Sip Count and Graph

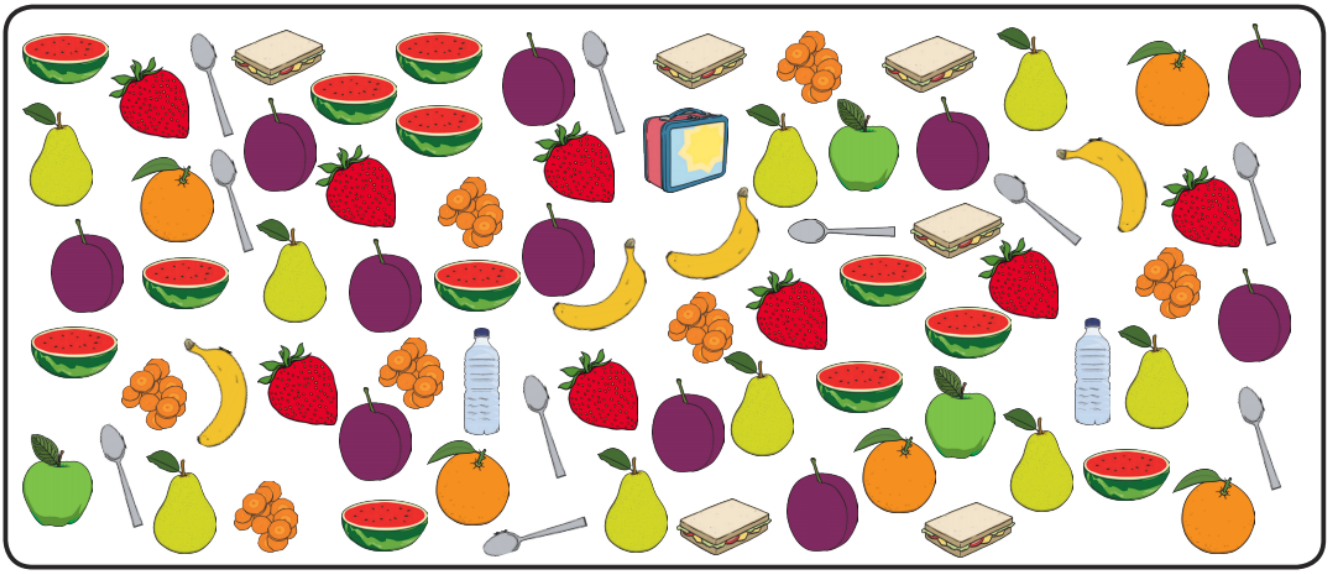

Count the objects and colour a box for each item.

12												
11												
10												
9												
8												
7												
6												
5												
4												
3												
2												
1												

Under the Sea

Missing Numbers

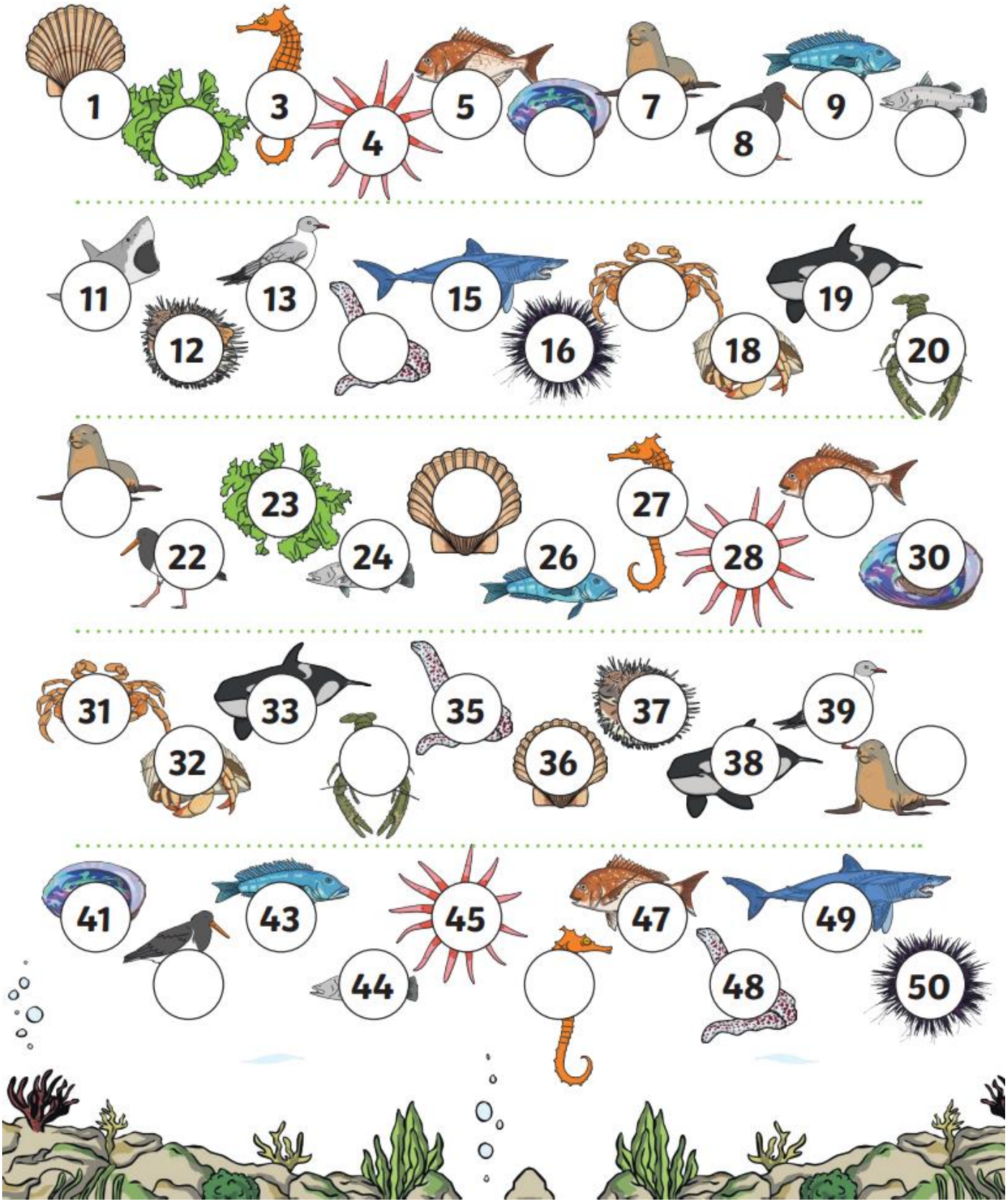

Write each missing number on the sea creatures.

Friday

How did you get there - Number Sentence

Code

PLUS 10

TAKE ONE

76

PLUS ONE

TAKE 10

Written as Words

Skip count on by 2's

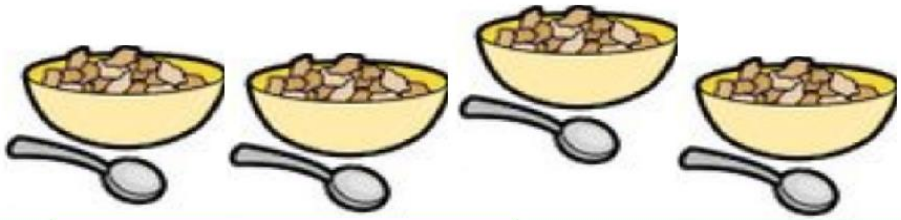

On Monday, Pat ate 4 bowls of cereal, Ashley ate 3 bowls and you ate 3 bowls. How many bowls of cereal did you eat altogether?

4 + 7 = ☐

8 + 6 = ☐

13 - 4 = ☐

It takes you 7 minutes to bake the first cookie and 10 minutes to bake the next one. How long did you bake for?

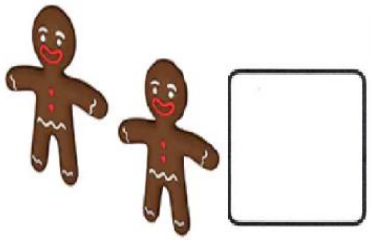

Mum makes 20 wraps and your family eat 3 of them. How many wraps are left?

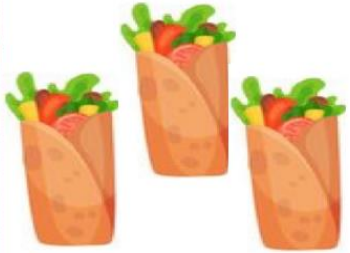

Count how much money you have.

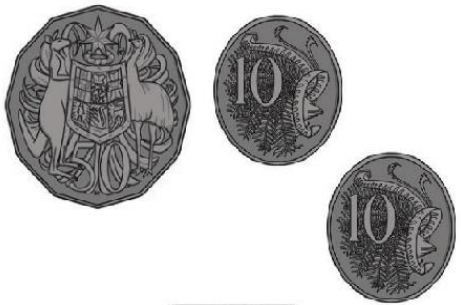

I have ☐ cents.

Complete the following sequences:

a) **20, ____, 40, ____, ____, 70, 80.**

b) **65, 60, ____, 50, 45, ____, ____, 30.**

c) **15, 20, ____, ____, 35, 40, ____, 50.**

d) **16, 18, ____, 22, ____, 26, ____, 30.**

Make 10 Cars

Complete the number sentence to make 10.

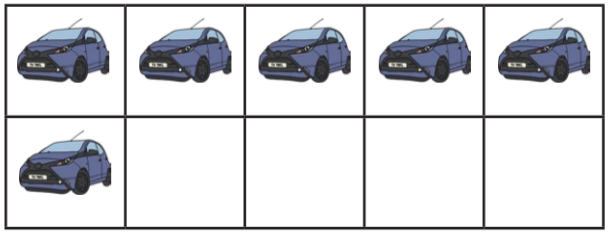

6 + ☐ = 10

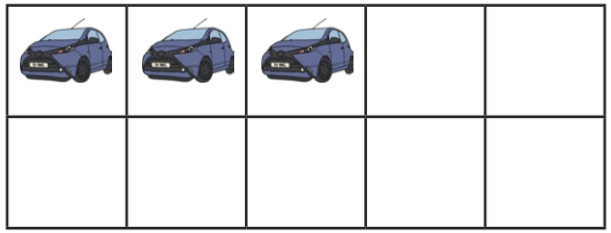

3 + ☐ = 10

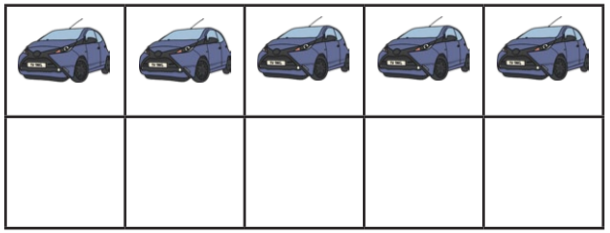

5 + ☐ = ☐

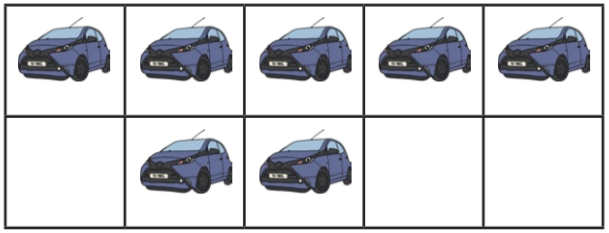

☐ + ☐ = ☐

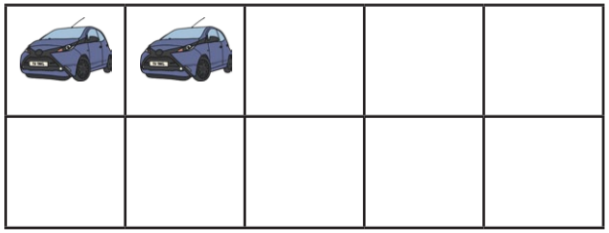

☐ + ☐ = ☐

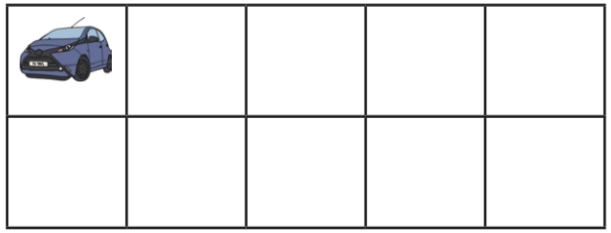

☐ + ☐ = ☐

Write your own number sentence: ☐ + ☐ =

Ronald the Rhino

Addition to 20 Colour by Number

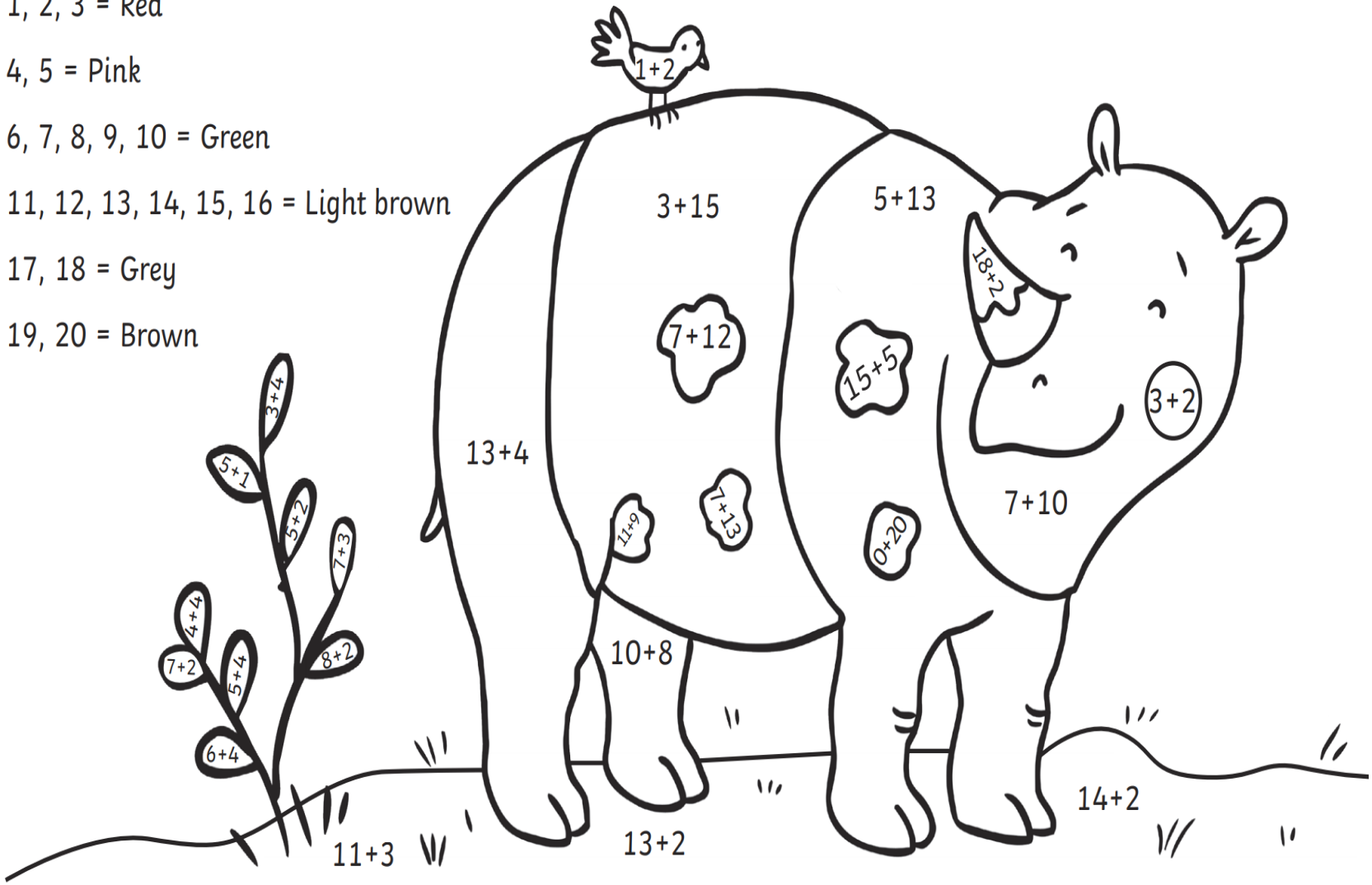

Solve the calculations to work out which colours to use.

1, 2, 3 = Red

4, 5 = Pink

6, 7, 8, 9, 10 = Green

11, 12, 13, 14, 15, 16 = Light brown

17, 18 = Grey

19, 20 = Brown

Booklet complete! Next page is simply extra Maths for those students who want an extra challenge and to keep their brains busy! Enjoy your weekend. ☺

Monday

1. 0 + 5 = ____

2. 9 – 2 = ____

3. 6 + 1 = ____

4. 217 = _____ hundreds, _____ tens, _____ ones.

5. Complete this counting pattern:
7, 9, 11, 13, _____, _____, _____

6. Gabriel has 5 apricots. If Gabriel buys 7 more apricots, how many apricots does he have altogether?

____

7. Subtract 2 from 6: ____

8. 20 cents + 5 cents = _____

9. At 9 o'clock, the hour hand points to _____.

10.

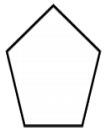

How many corners does this shape have?

Tuesday

1. 3 – 1 = ____

2. 8 + 9 = ____

3. 4 + 8 = ____

4. Write these numbers in order from smallest to largest: 49, 3, 94, 71. _____

5. Complete this counting pattern:
7, 9, 11, 13, _____, _____, _____

6. Take 6 away from 9: ____

7. In a group of 10 students, 6 would like to play cricket and the rest want to play softball. How many want to play softball? ____

8.

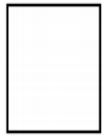

Draw a line to split this shape in half.

9.

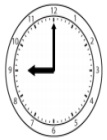

What digital time does the clock show? _____

10.

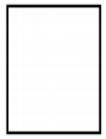

Circle the corners on this shape.

Wednesday

1. 3 – 3 = ____

2. 7 + 3 = ____

3. 3 + 8 = ____

4. Write the number showing 1 tens and 5 ones.

____

5. Complete this counting pattern:
7, 9, 11, 13, _____, _____, _____

6. Take 7 away from 7: ____

7. Alyssa has 6 apples. If Alyssa buys 2 more apples, how many apples does she have altogether? ____

8.

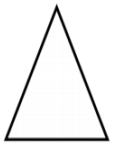

Colour in half of this shape:

9.

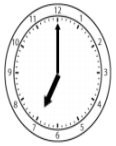

What digital time does the clock show? _____

10.

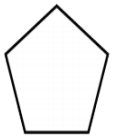

How many corners does this shape have?

Thursday

1. 6 + 7 = ____

2. 8 – 8 = ____

3. 2 + 1 = ____

4. What is the number in the ones place in 21?

____

5. Complete this counting pattern:
8, 13, 18, 23, _____, _____, _____

6. Kayla has 2 avocados. If Kayla buys 6 more avocados, how many avocados does she have altogether? ____

7. What is the sum of 8 and 9? ____

8.

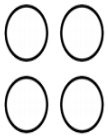

Colour in half of these circles.

9. At 9 o'clock, the hour hand points to _____.

10.

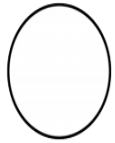

How many sides does a circle have?