Plattsburg Public School

Learning from Home Numeracy

KC Limes

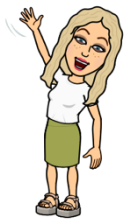

FRIDAY

Friday 13th August 2021

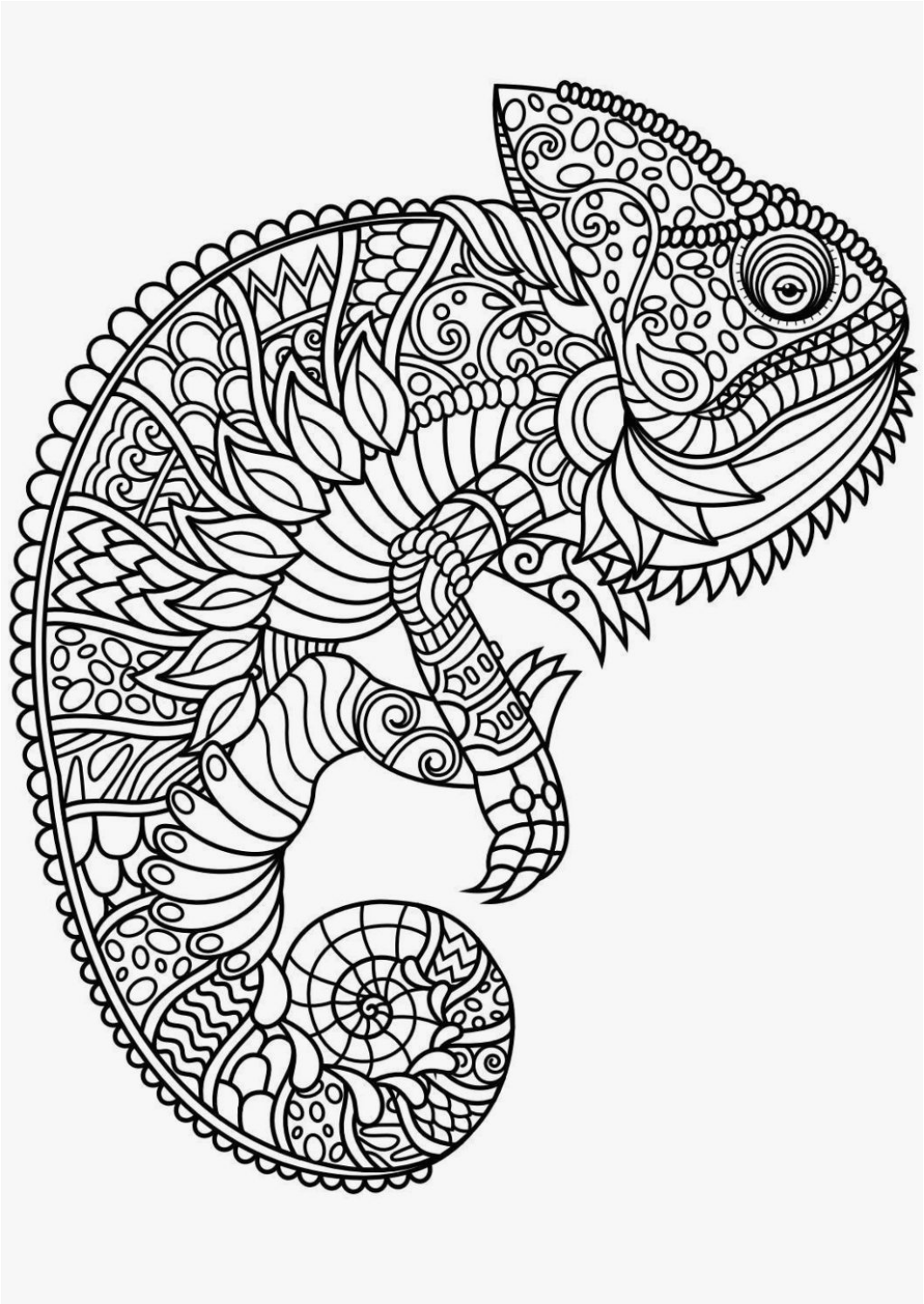

Friends Of Ten

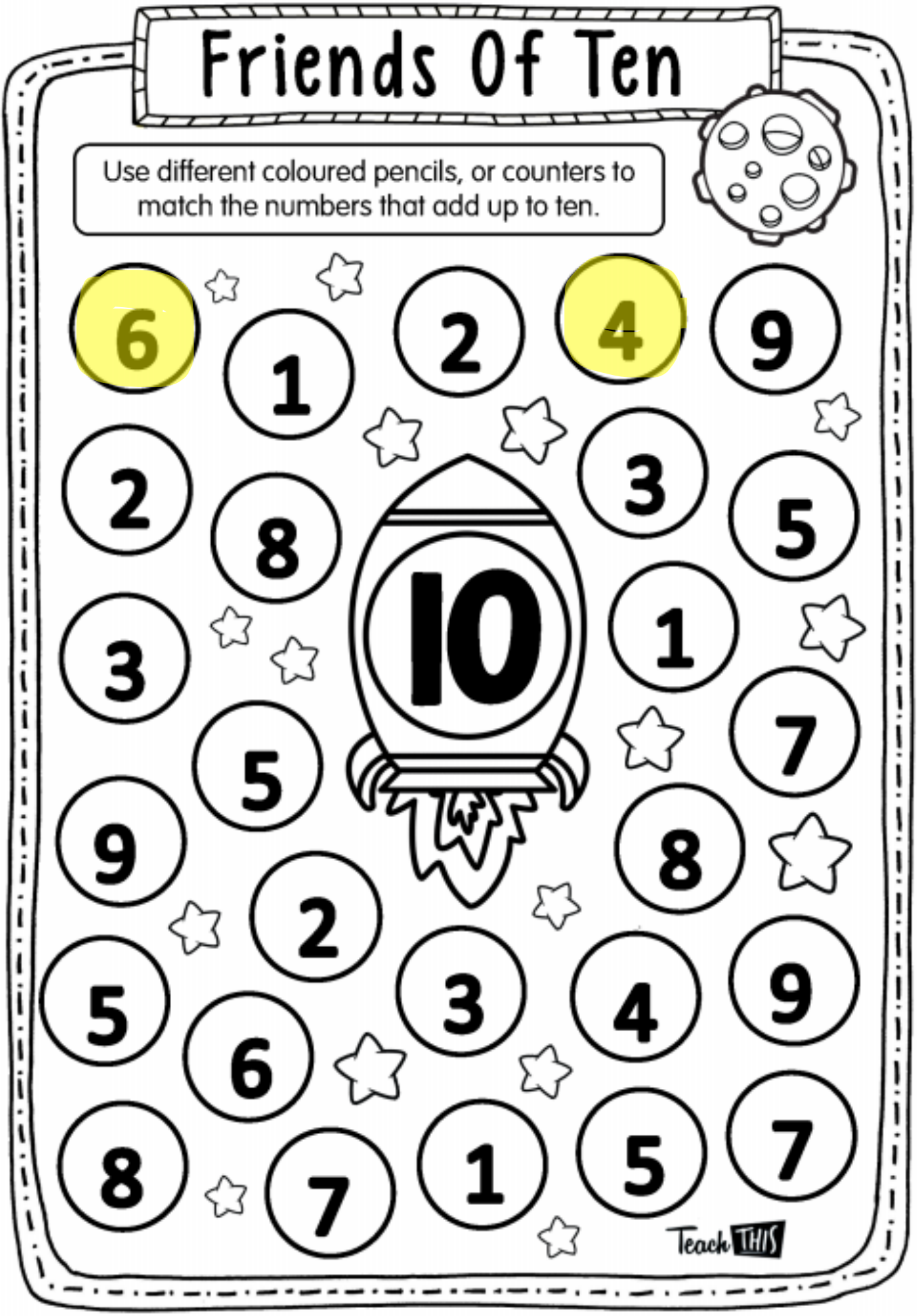

Use different coloured pencils, or counters to match the numbers that add up to ten.

Before and After 0 -30

Place the missing numbers on the number line.

Name: _____

Teach THIS

				8				

				5				

				12				

				4				

				17				

				20				

				26				

Ordinal Numbers

Color in the 9th mouse.

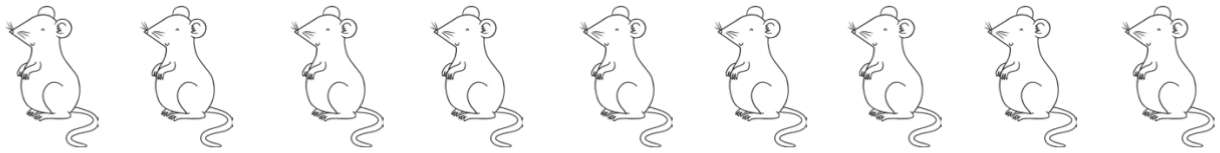

Color in the 4th turtle.

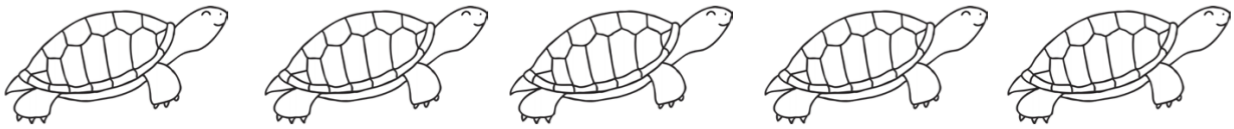

Color in the 1st butterfly.

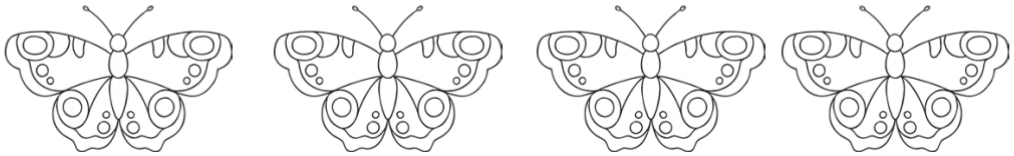

Color in the 3rd chicken.

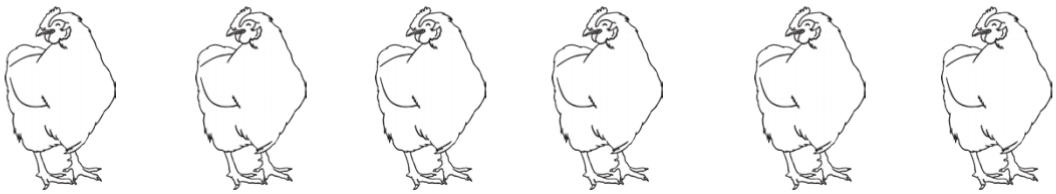

Color in the 7th dog.

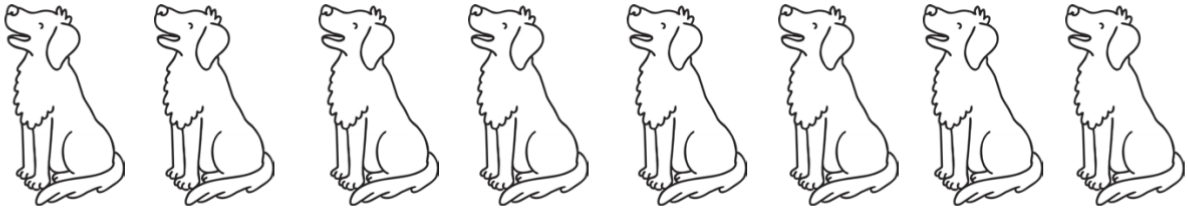

Color in the 10th snake.

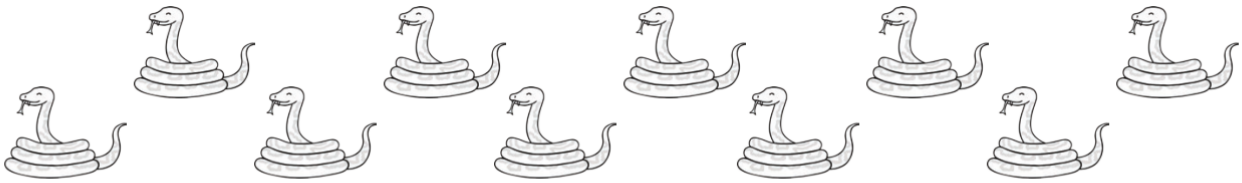

visit twinkl.com

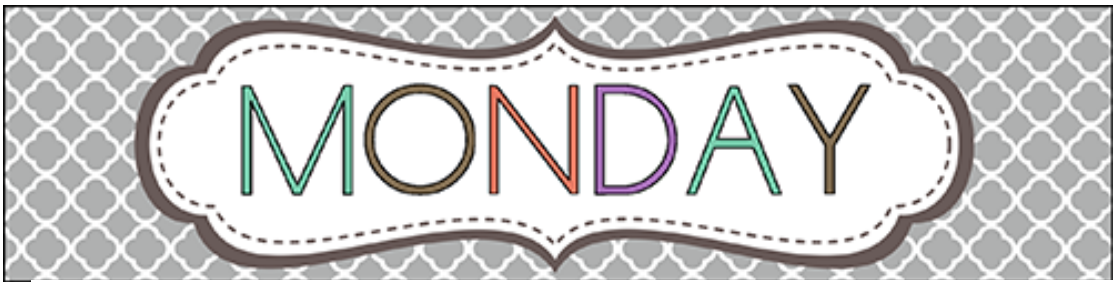

Monday 16th August 2021

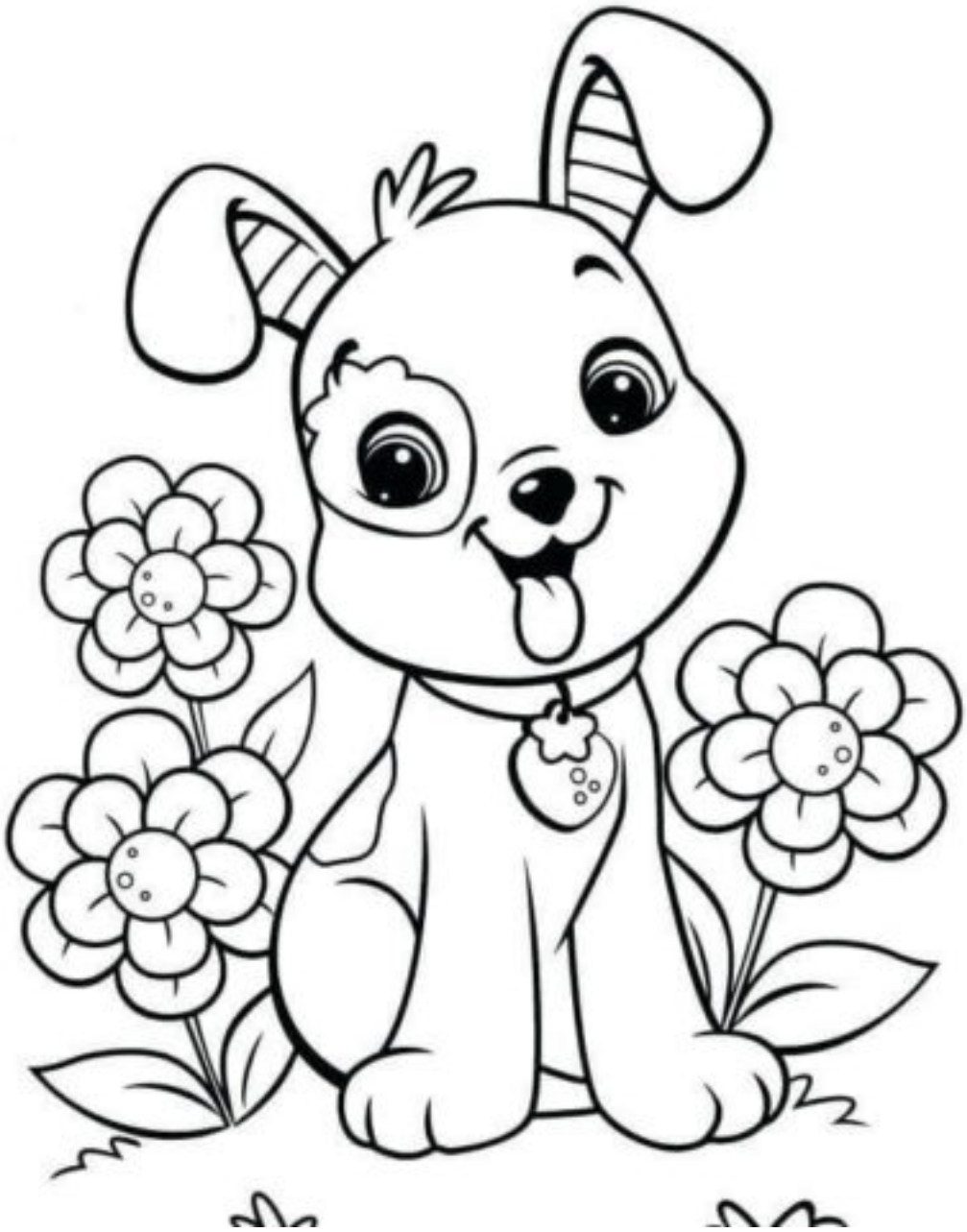

Addition Facts to 20

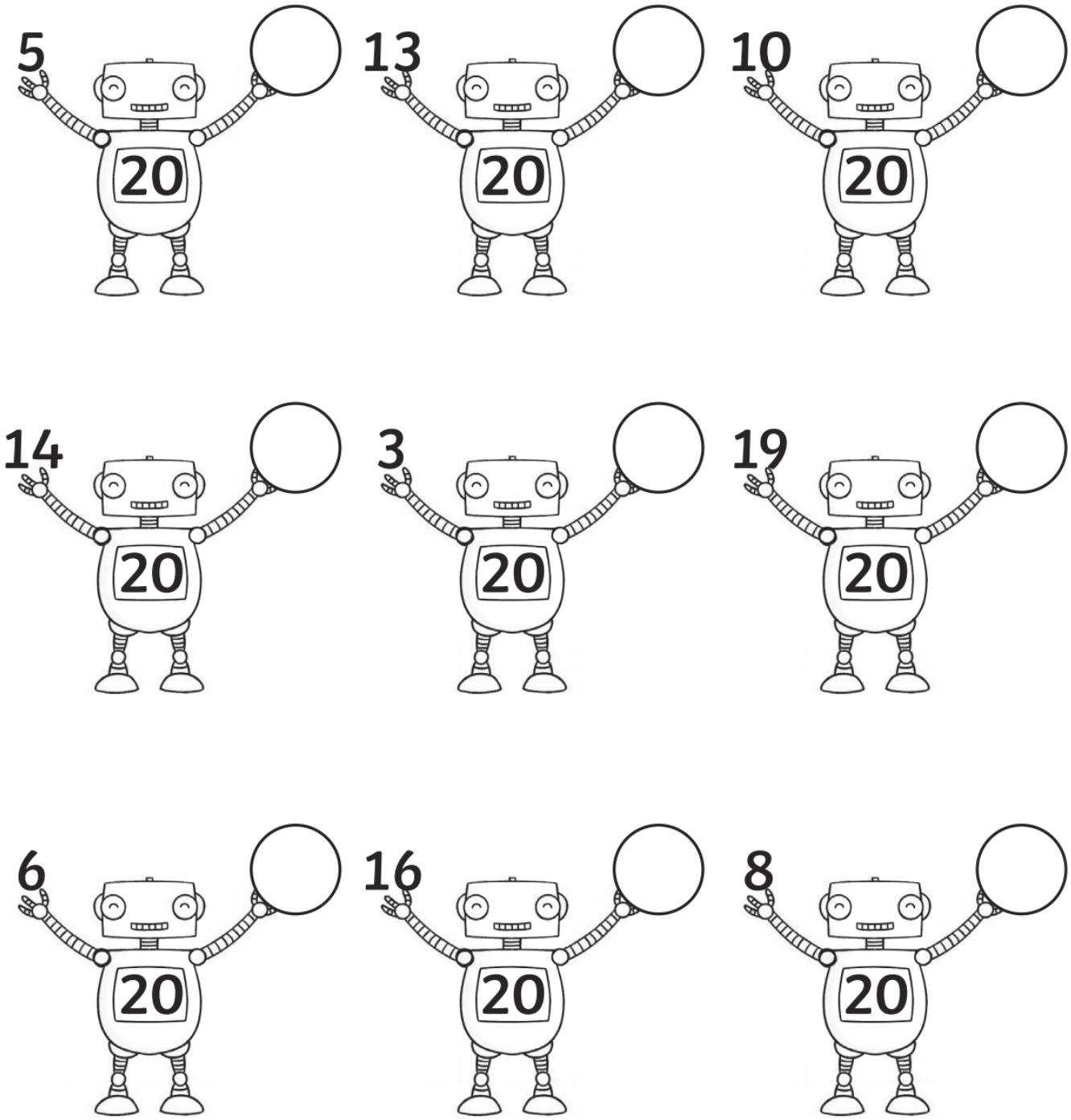

Can you find the missing addition fact to make 20 in the robot's tummy?

Expanding Numbers to 100

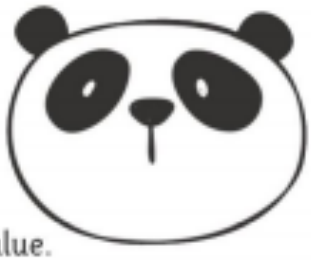

Use these expanders to group these numbers and show place value.

1.	42		Tens		Ones
2.	75		Tens		Ones
3.	15		Tens		Ones
4.	3		Tens		Ones
5.	10		Tens		Ones
6.	99		Tens		Ones
7.	42		Tens		Ones
8.	86		Tens		Ones

Teach THIS

Dot to Dot 1-50

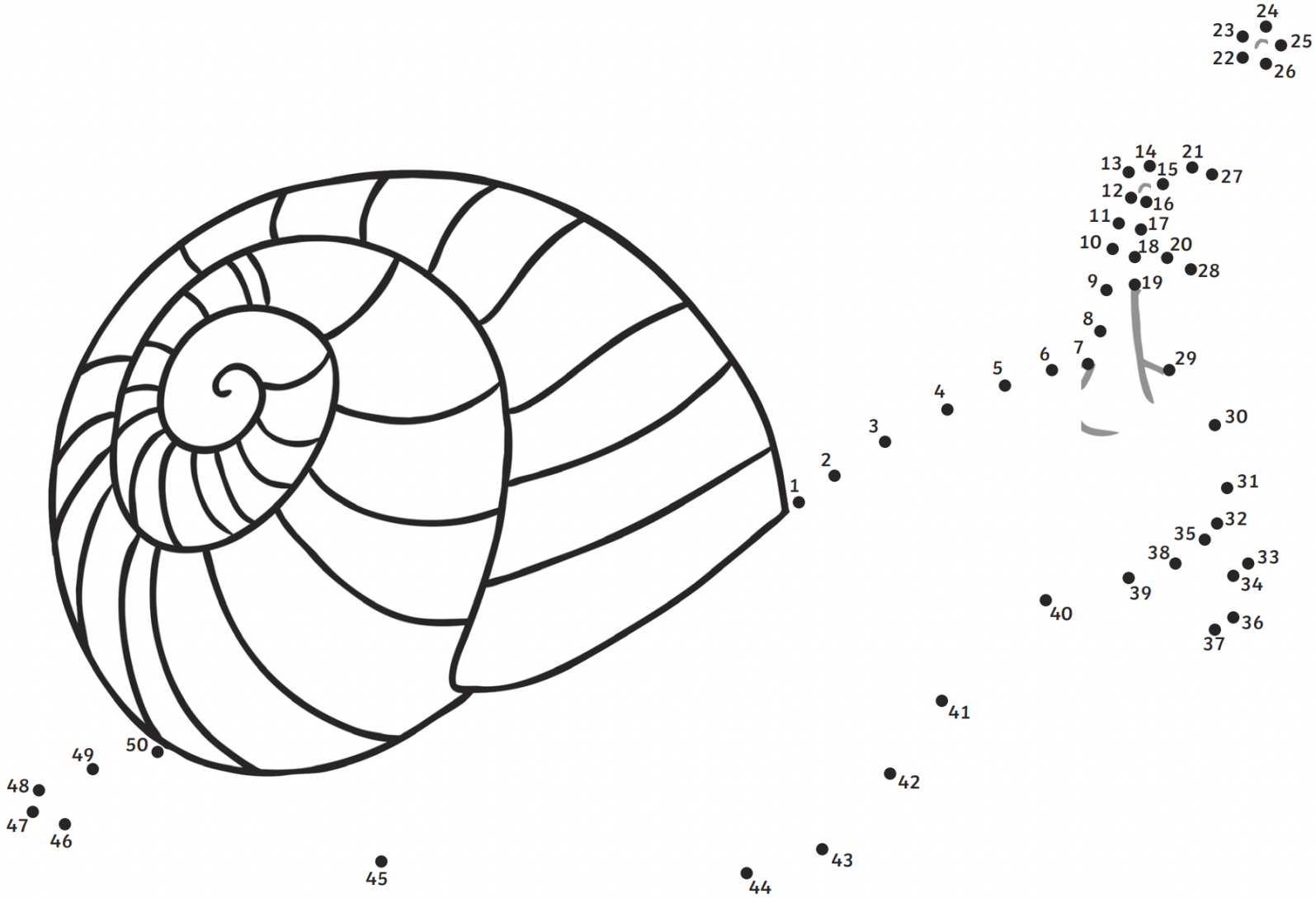

visit twinkl.com

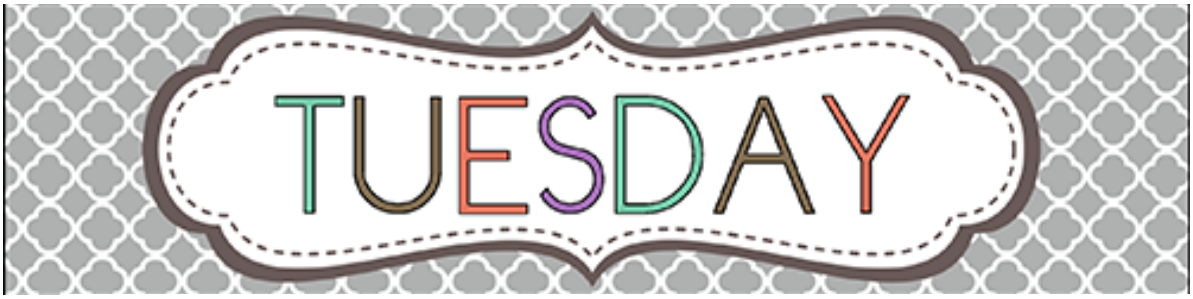

Tuesday 17th August 2021

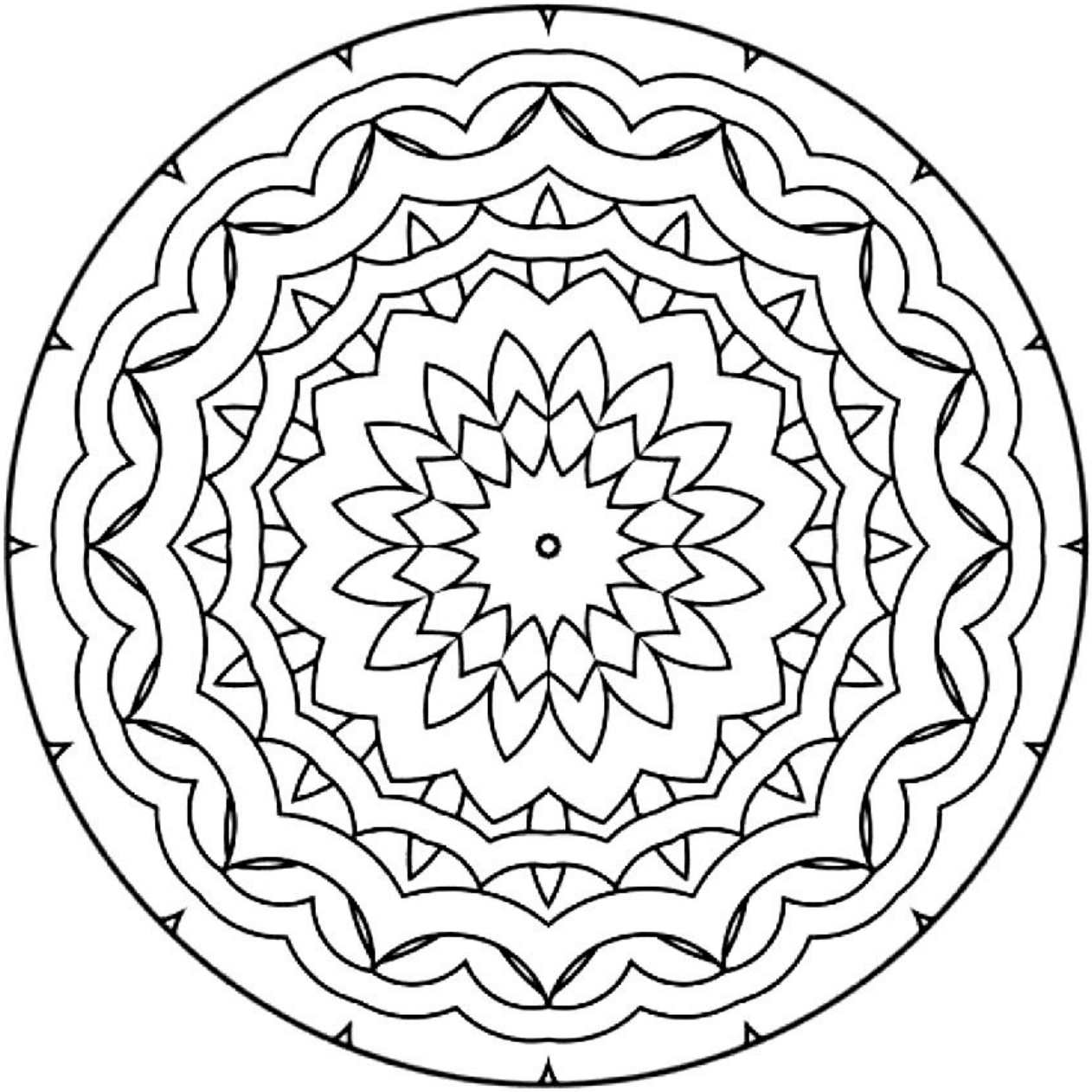

Skyscraper Place Value

Name _____

Directions: Cut and paste the boxes under the correct numbers.

16

12

19

15

13

14

18

17

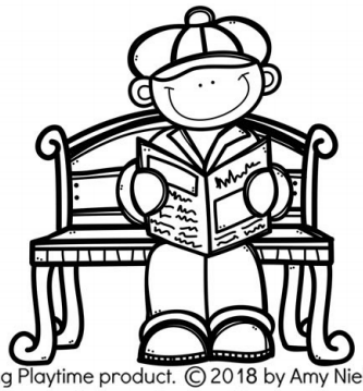

A Planning Playtime product. © 2018 by Amy Nielson

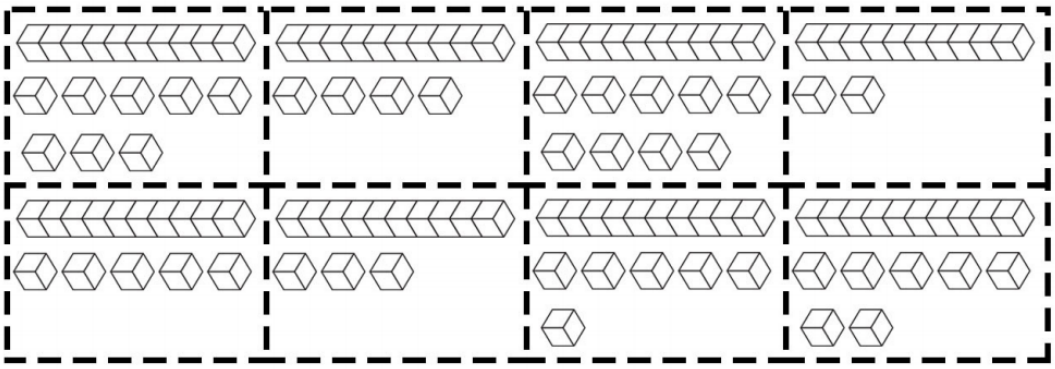

Dinosaur Ordinal Numbers

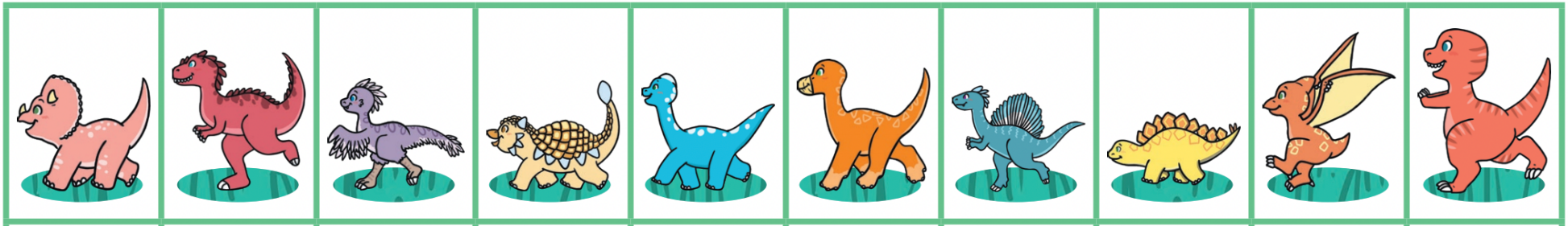

Can you cut out and stick the ordinal numbers in the boxes below to show the order of the dinosaurs?

visit twinkl.com

5th	8th	1st	4th	7th	6th	2nd	10th	3rd	9th

Dot to Dot 1-50

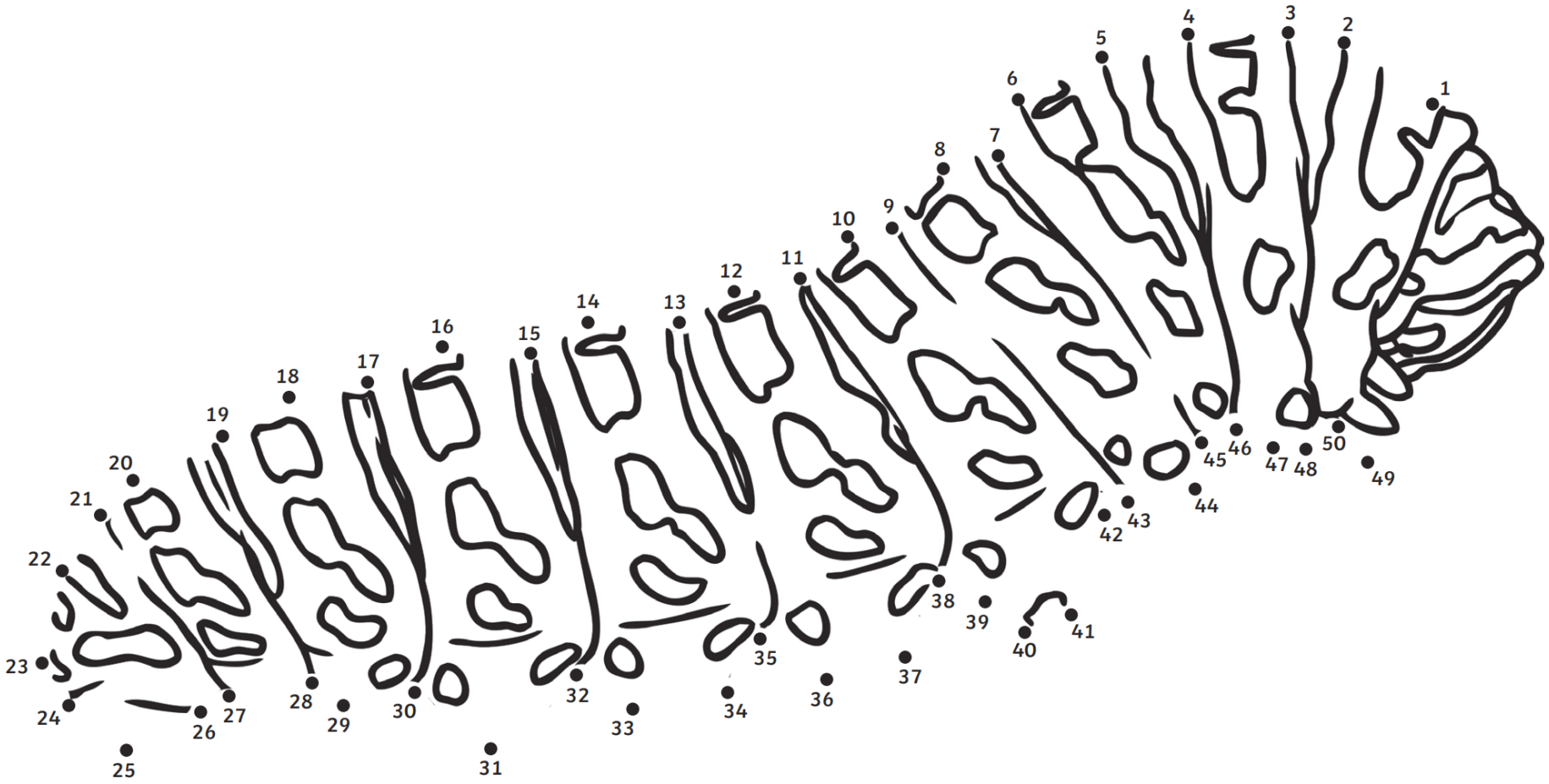

visit twinkl.com

The Cautious Caterpillar

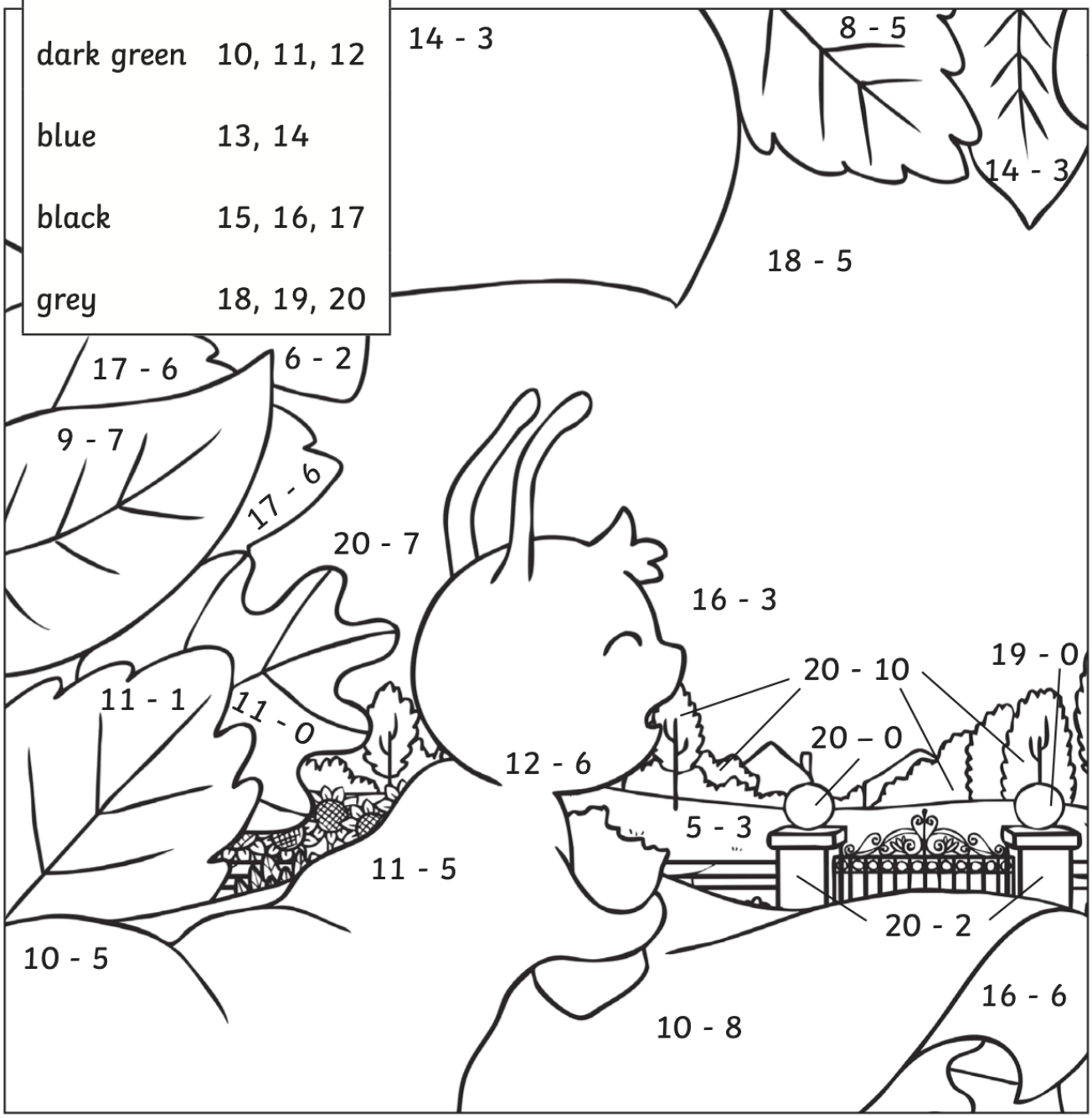

Subtraction up to 20 Colour by Number

Solve the calculations to work out which colours to use.

light green	2, 3, 4
yellow	5, 6, 7, 8
dark green	10, 11, 12
blue	13, 14
black	15, 16, 17
grey	18, 19, 20

WEDNESDAY

Wednesday 18th August 2021

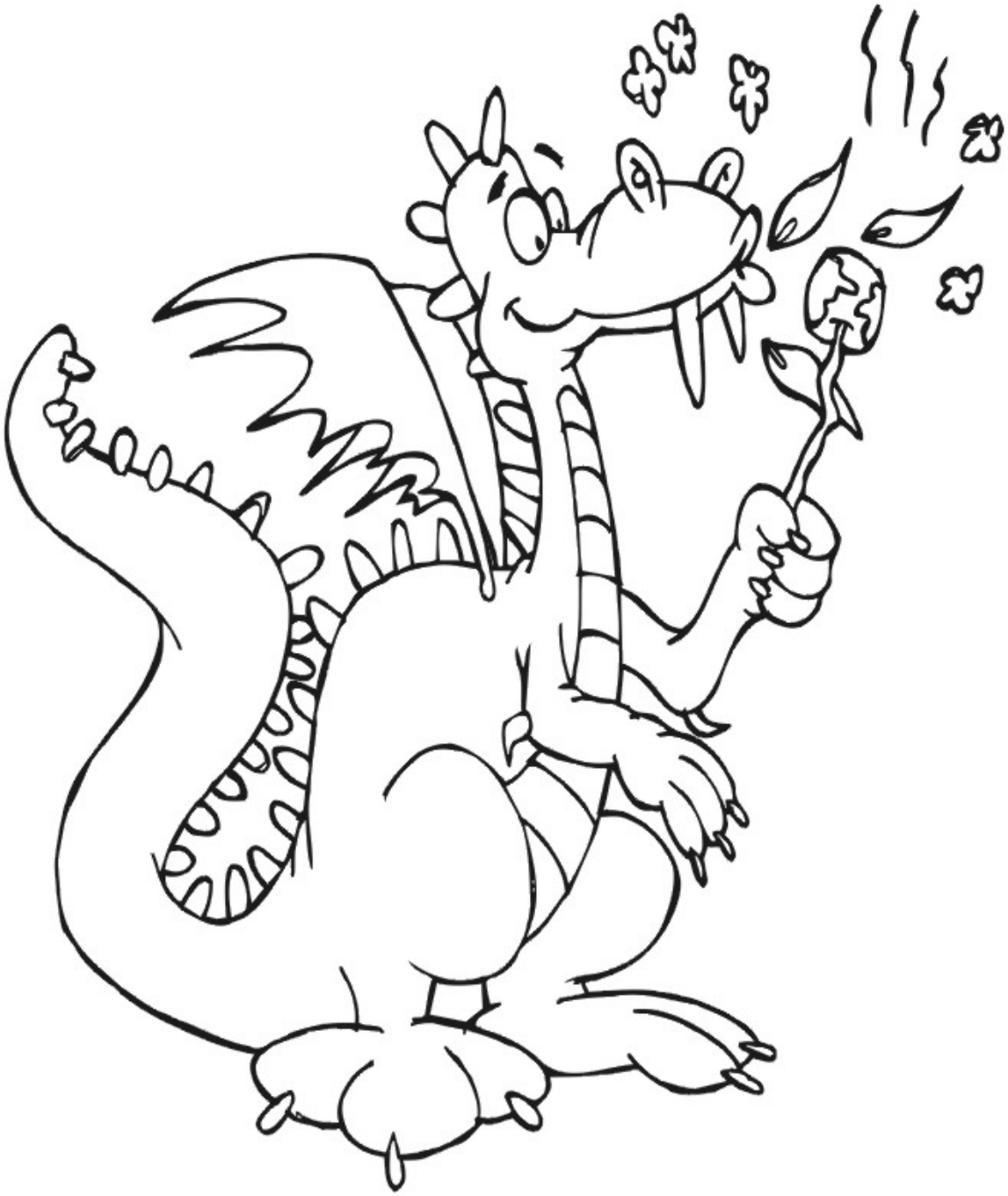

Name _____

Add the Ones
Apple Seeds

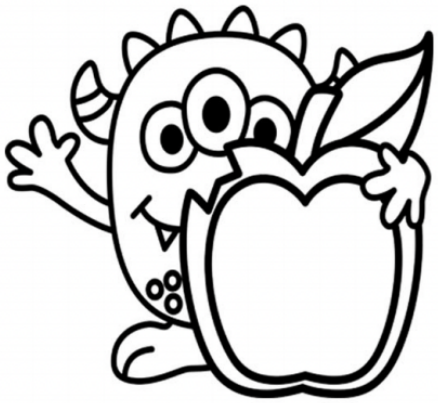

Directions: Count by ones to add the missing seeds to the tens.

15

12

16

19

13

18

14

17

A Planning Playtime product. © 2018 by Amy Nielson

Summer Number Activity

Number Six

Trace.

6 6 6 6

Colour black.

six

Colour 6 suns in the ten frame.

Colour or circle all the 6s.

0 6 4 6 9 3 6

1 6 8 4 6 5

Colour six goggles.

visit twinkl.com.au

Summer Number Activity

Number Seven

Trace.

7 7 7 7

Colour brown.

seven

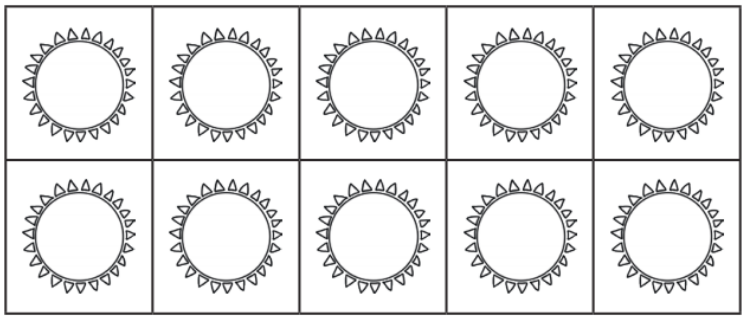

Colour 7 suns in the ten frame.

Colour or circle all the 7s.

4 3 7 7 0 2 7

7 6 5 7 8 7

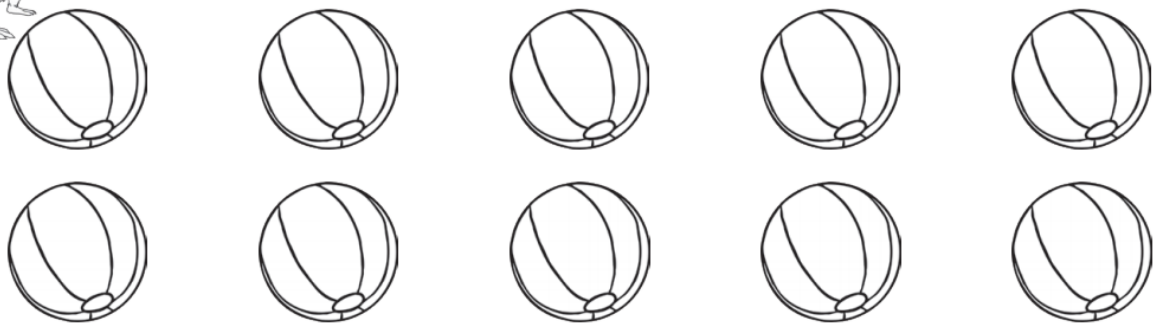

Colour seven beach balls.

visit twinkl.com.au

The Cautious Caterpillar

Subtraction up to 20 Colour by Number

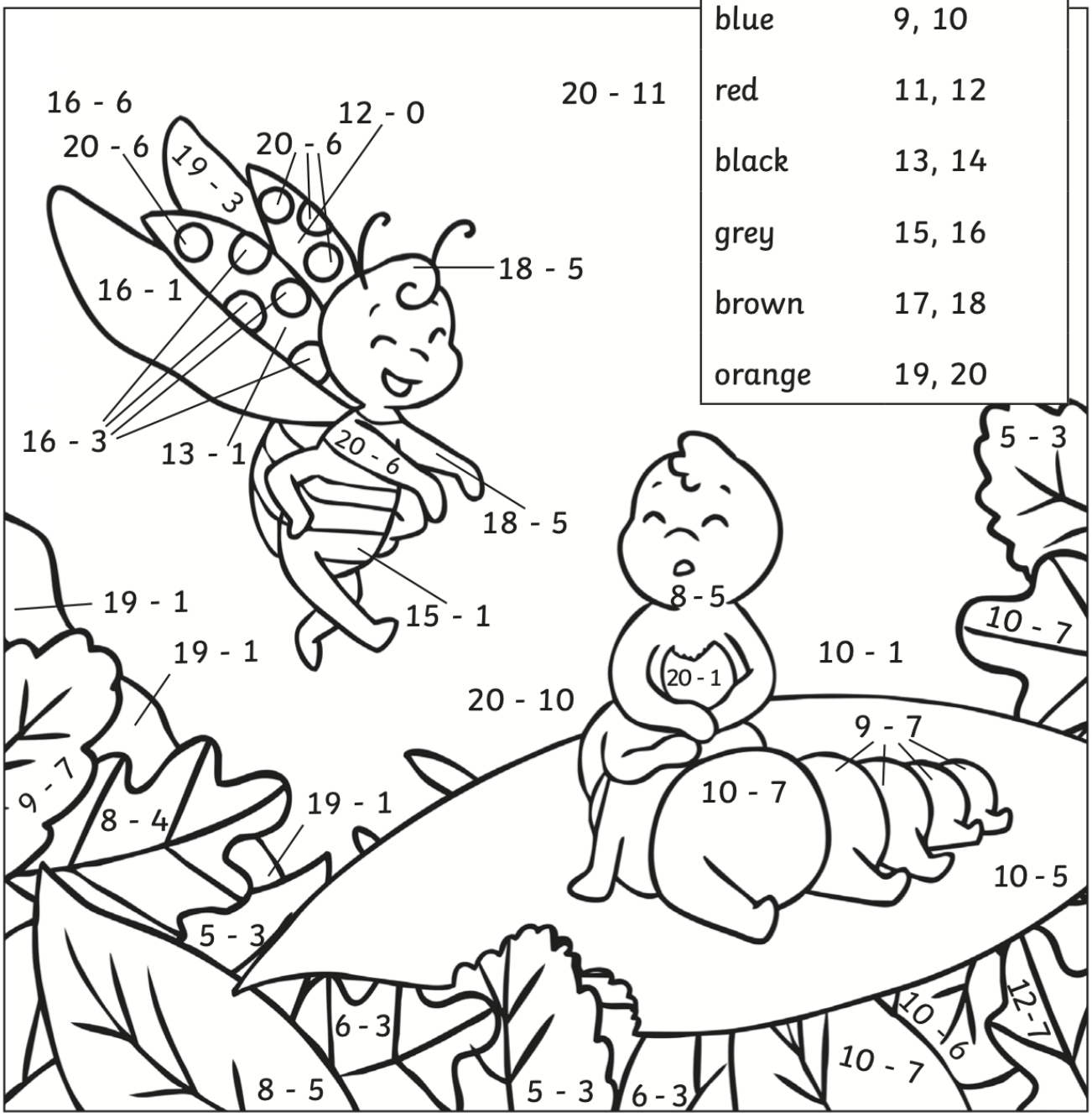

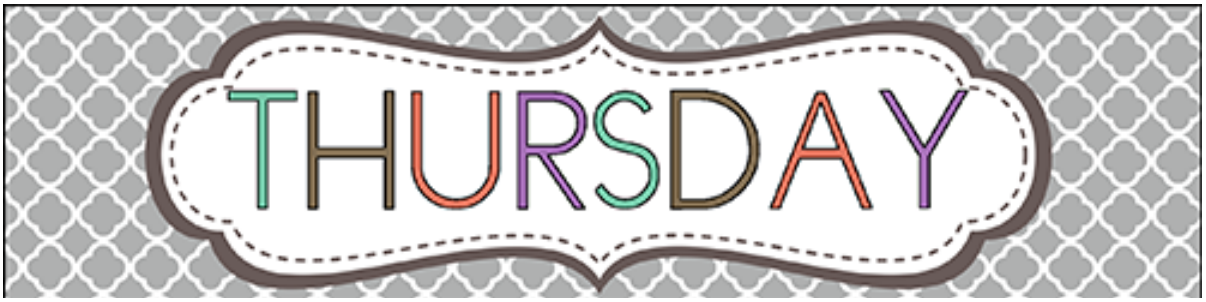

Solve the calculations to work out which colours to use.

light green	2, 3, 4
dark green	5, 6, 7, 8
blue	9, 10
red	11, 12
black	13, 14
grey	15, 16
brown	17, 18
orange	19, 20

Thursday 19th August 2021

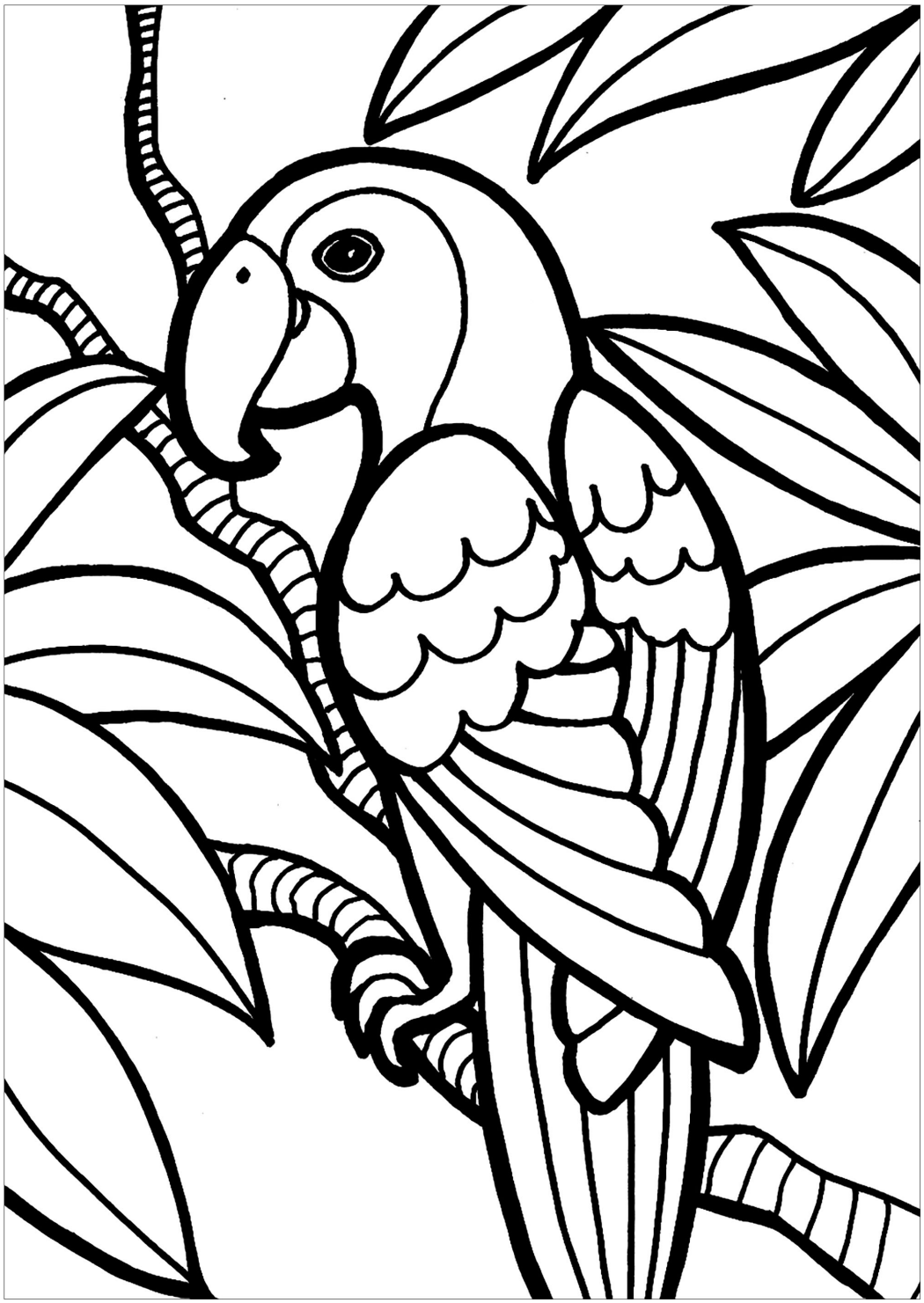

Name _____

Ten's Friends
Place Value

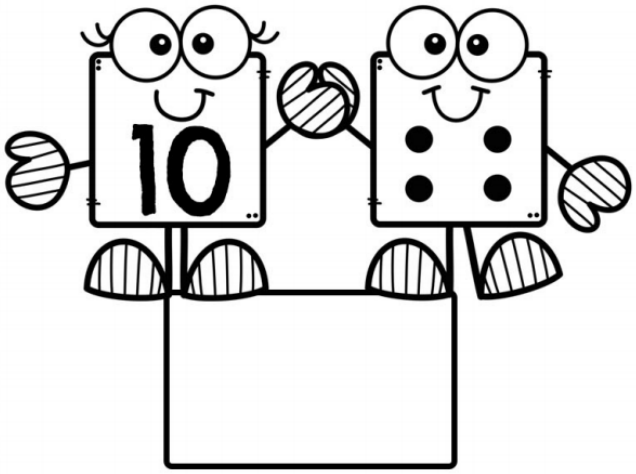

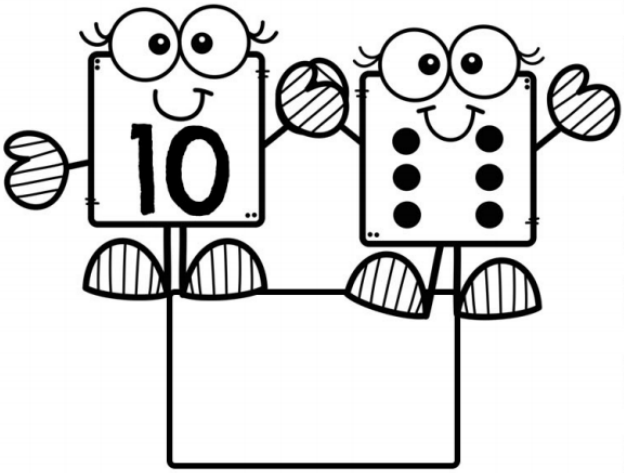

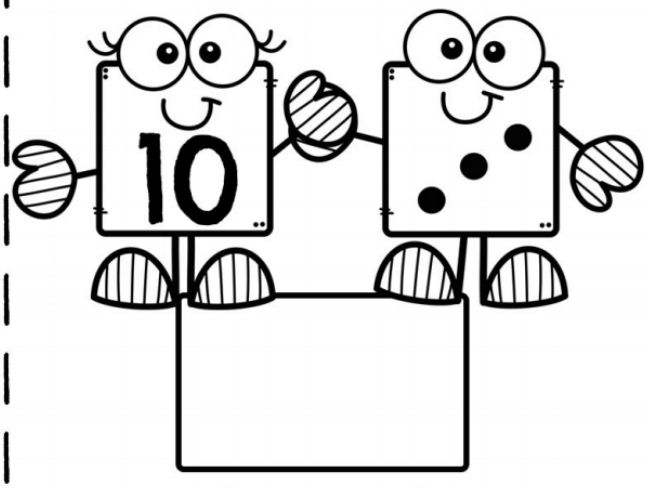

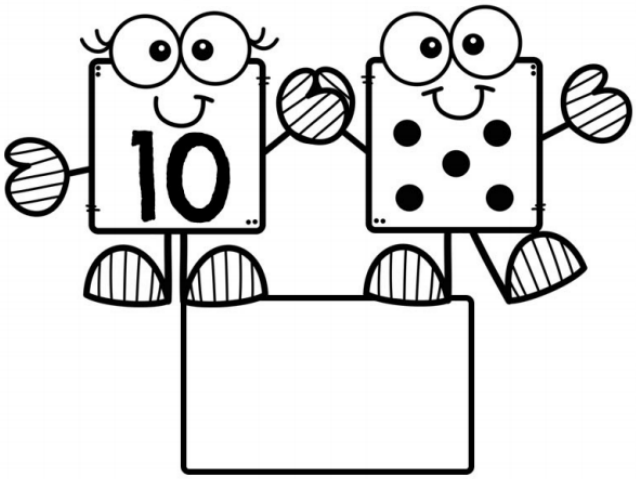

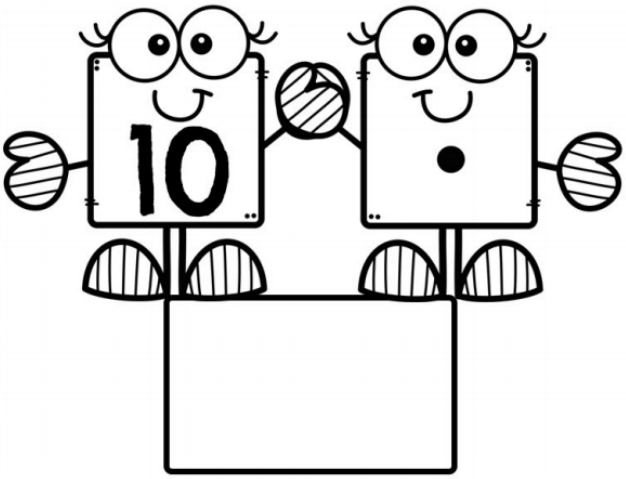

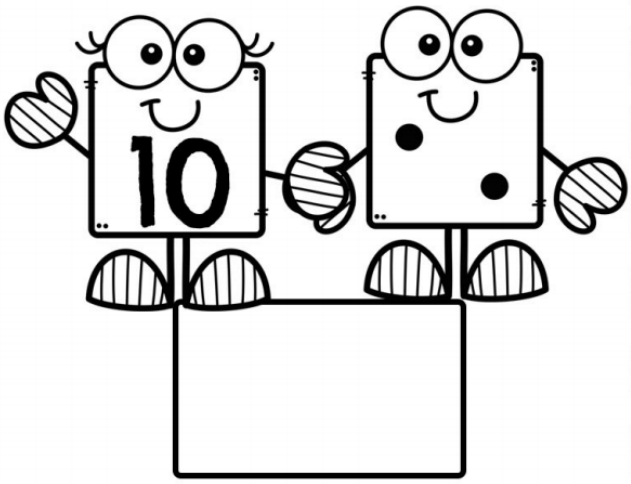

Directions: Add the ten and ones. Write the number.

A Planning Playtime product ©2018 by Amy Nielson

Ordinal Number Names

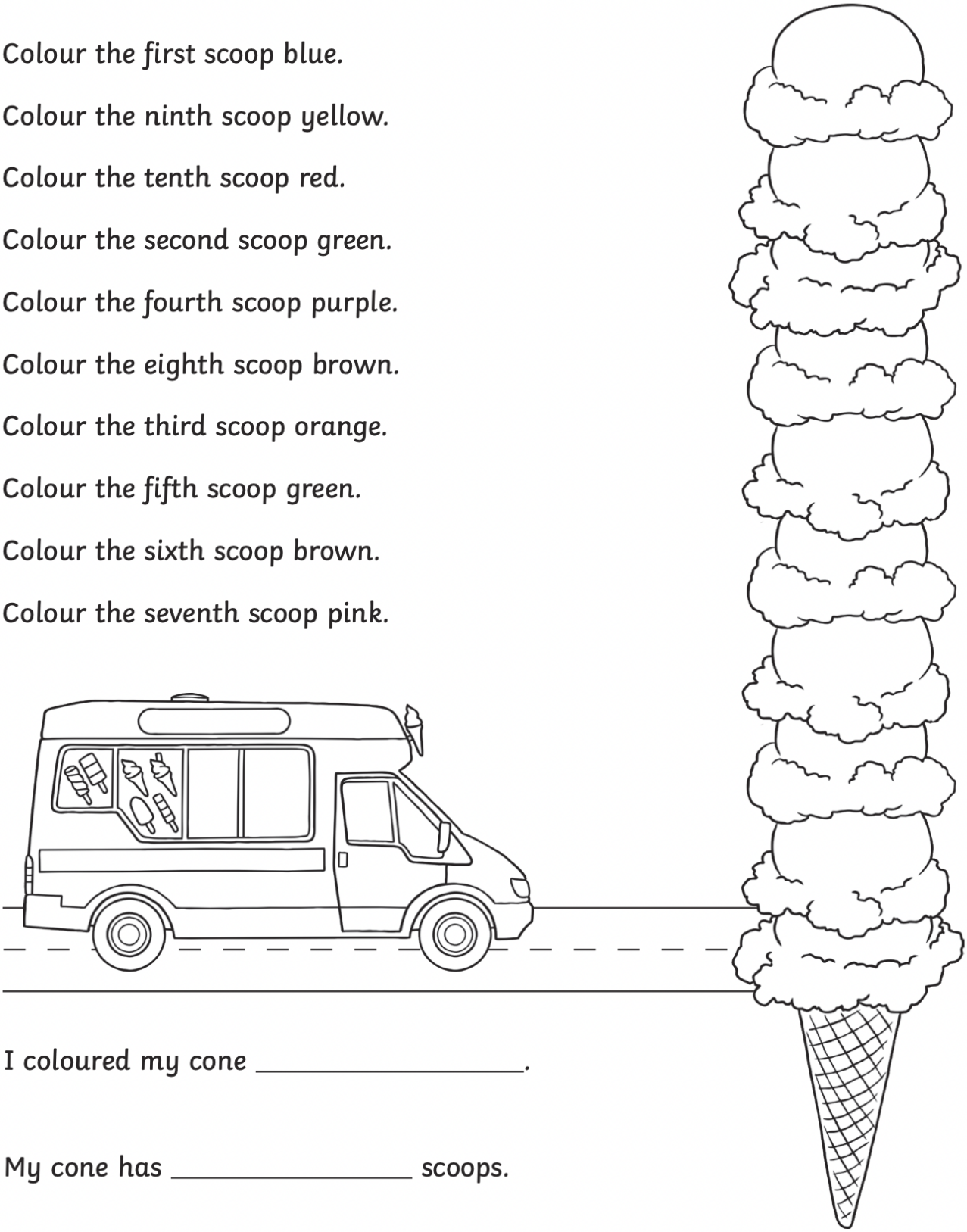

Colour the first scoop blue.

Colour the ninth scoop yellow.

Colour the tenth scoop red.

Colour the second scoop green.

Colour the fourth scoop purple.

Colour the eighth scoop brown.

Colour the third scoop orange.

Colour the fifth scoop green.

Colour the sixth scoop brown.

Colour the seventh scoop pink.

I coloured my cone _____.

My cone has _____ scoops.

Summer Number Activity

Number Eight

Trace.

8 8 8 8

Colour green.

eight

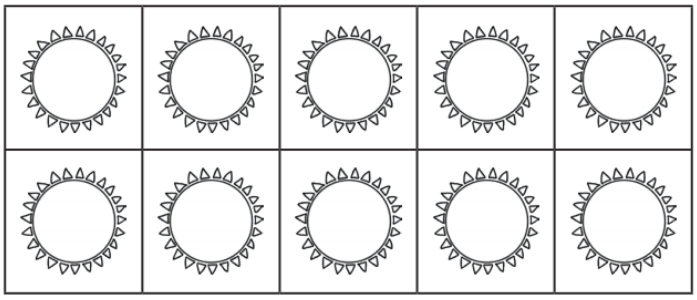

Colour 8 suns in the ten frame.

Colour or circle all the 8s.

5 8 8 7 8 3 8

6 8 5 2 8 0

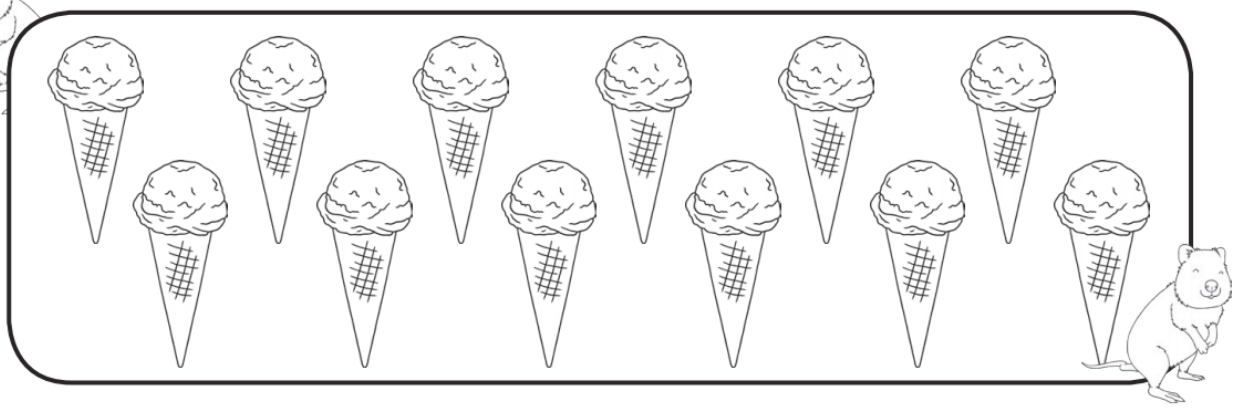

Colour eight ice cream cones.

visit twinkl.com.au

Summer Number Activity

Number Nine

Trace.

9 9 9 9

Colour purple.

nine

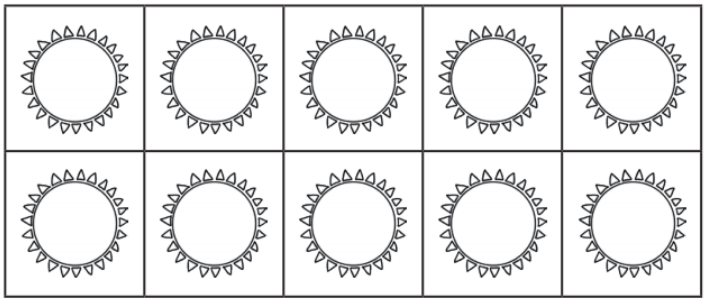

Colour 9 suns in the ten frame.

Colour or circle all the 9s.

9 4 9 5 1 2 9

7 9 5 9 9 0

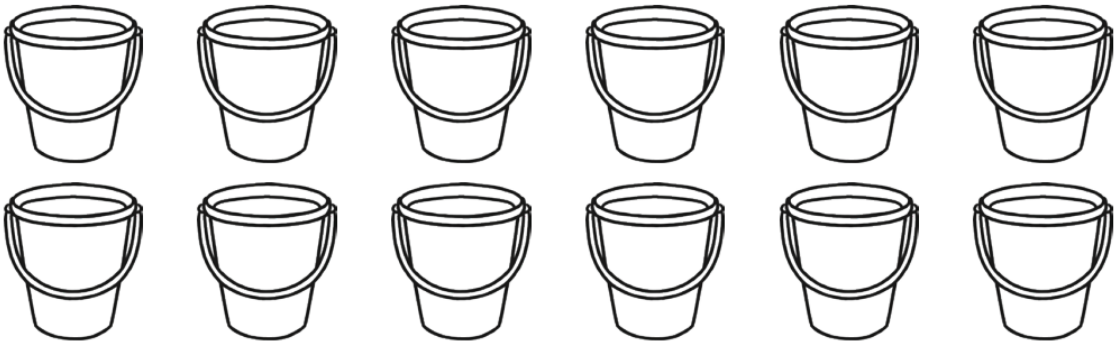

Colour nine sand buckets.

visit twinkl.com.au

Summer Number Activity

Number Ten

Trace.

10 10 10

Colour yellow.

ten

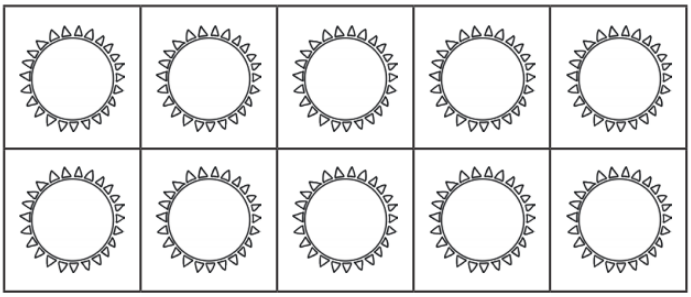

Colour 10 suns in the ten frame.

Colour or circle all the 10s.

3 10 1 10 4 7 10

10 9 5 10 8 0

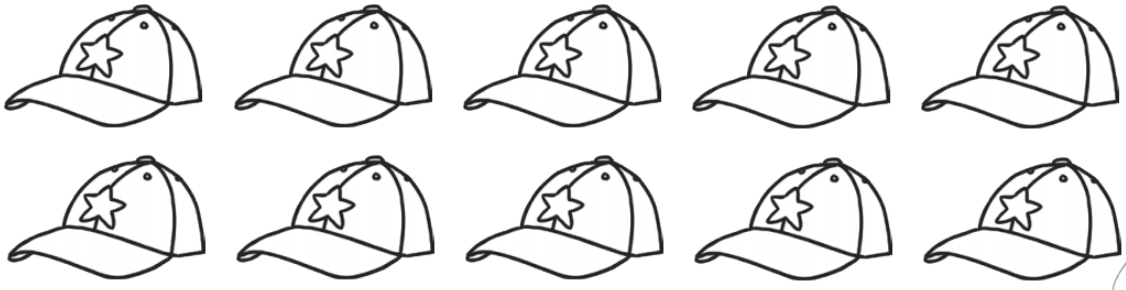

Colour ten hats.

visit twinkl.com.au

Dot to Dot 1-50

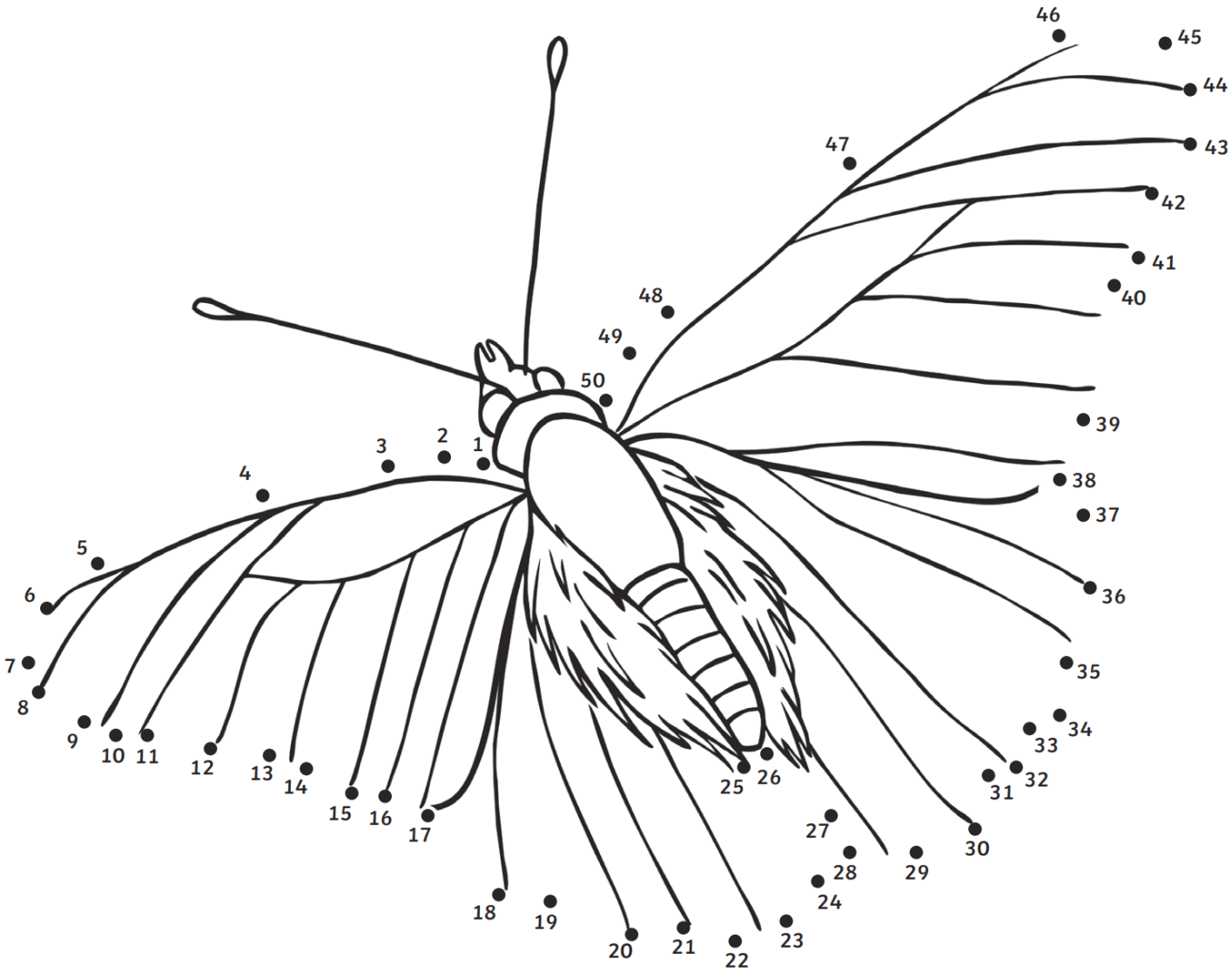

visit twinkl.com

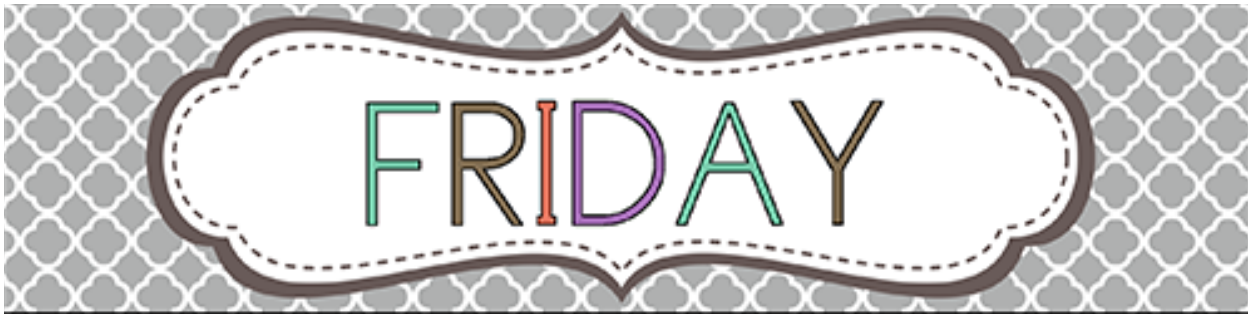

Friday 20th August 2021

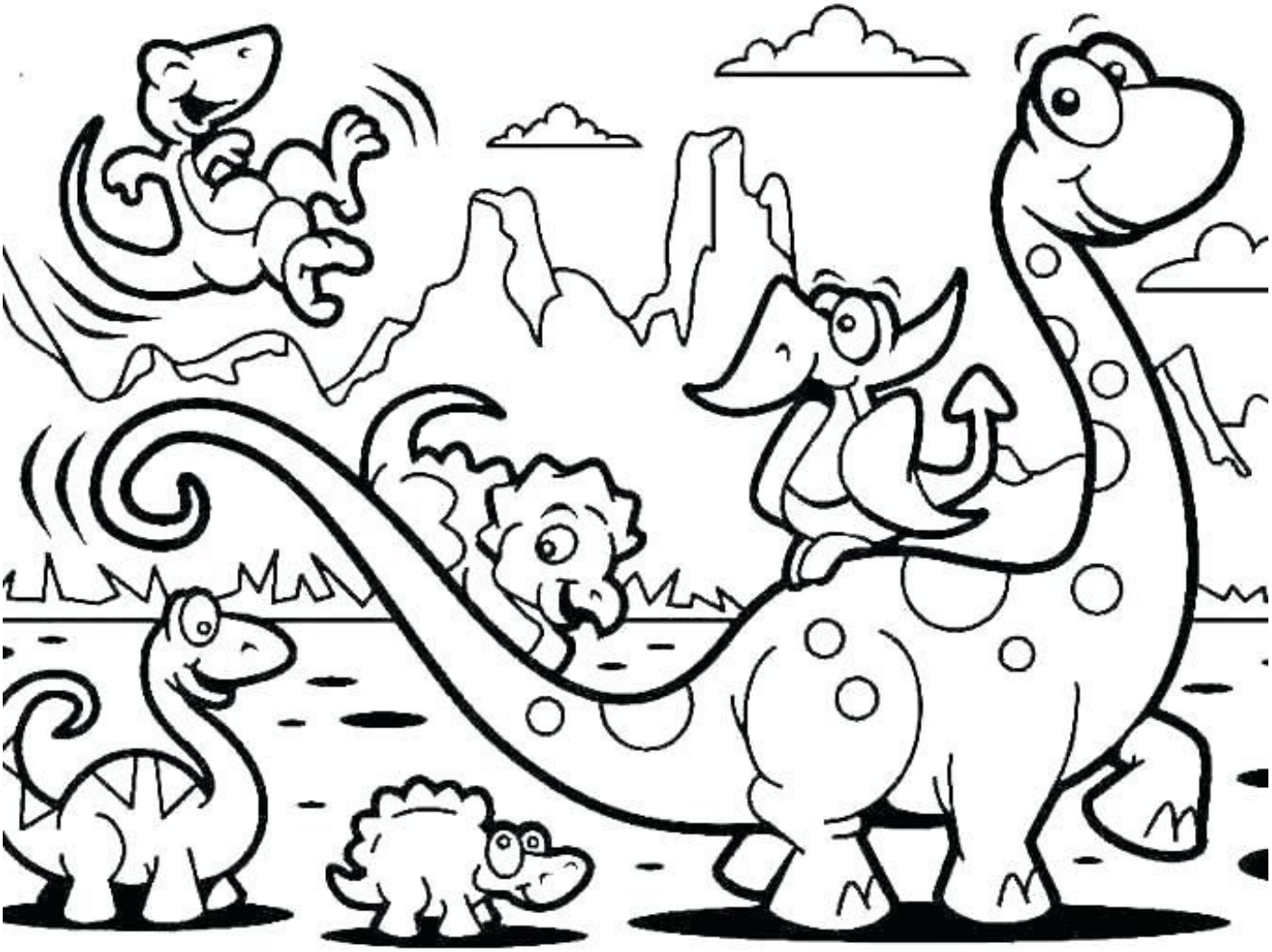

Name _____

Penguin Place Value

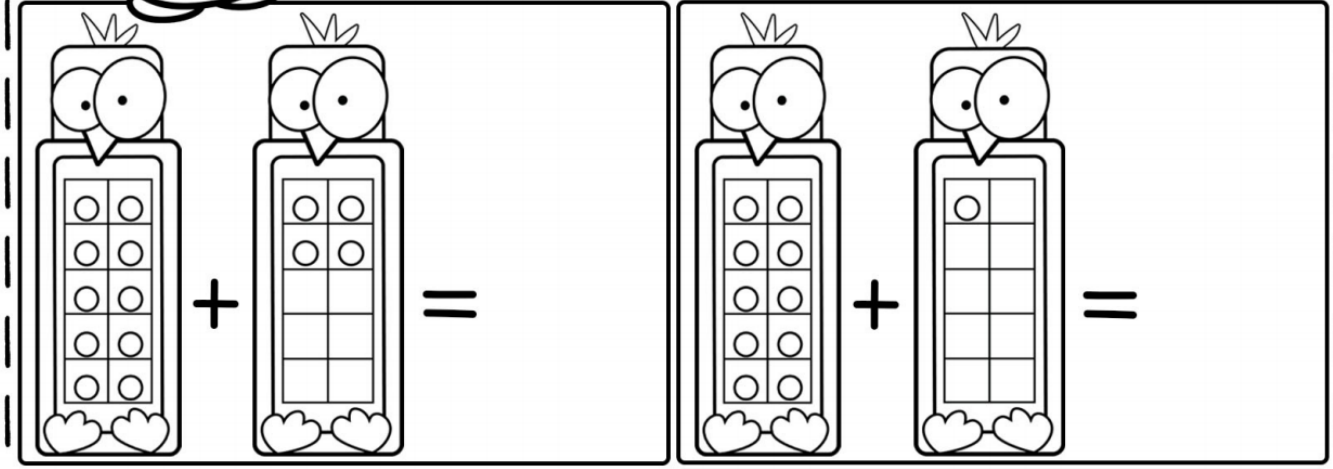

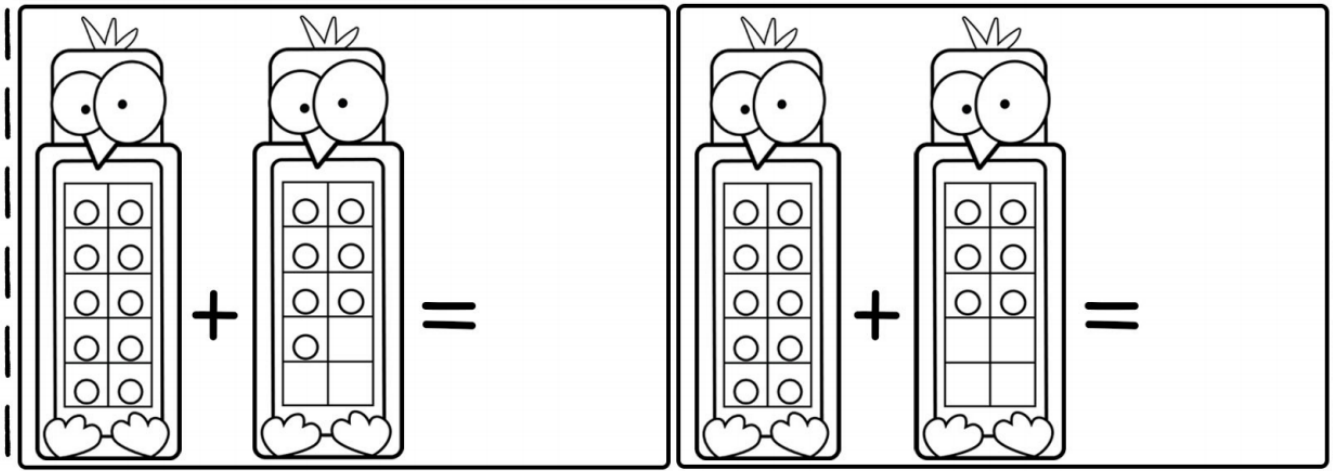

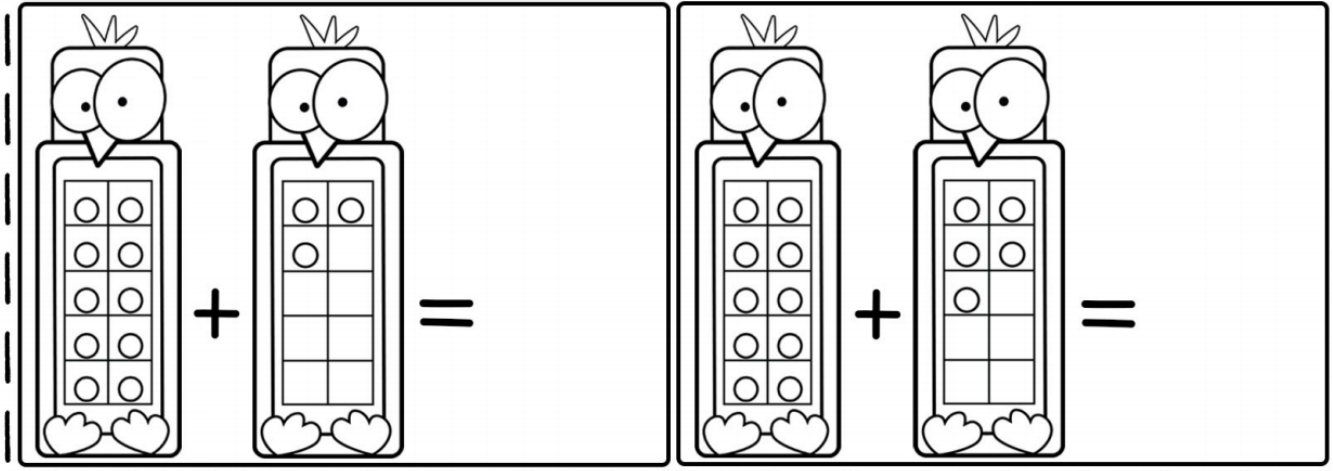

Directions: Color the circles in the 10 frames.
Write the number.

A Planning Playtime product. © 2018 by Amy Nielson

Ronald the Rhino

Addition to 20 Colour by Number

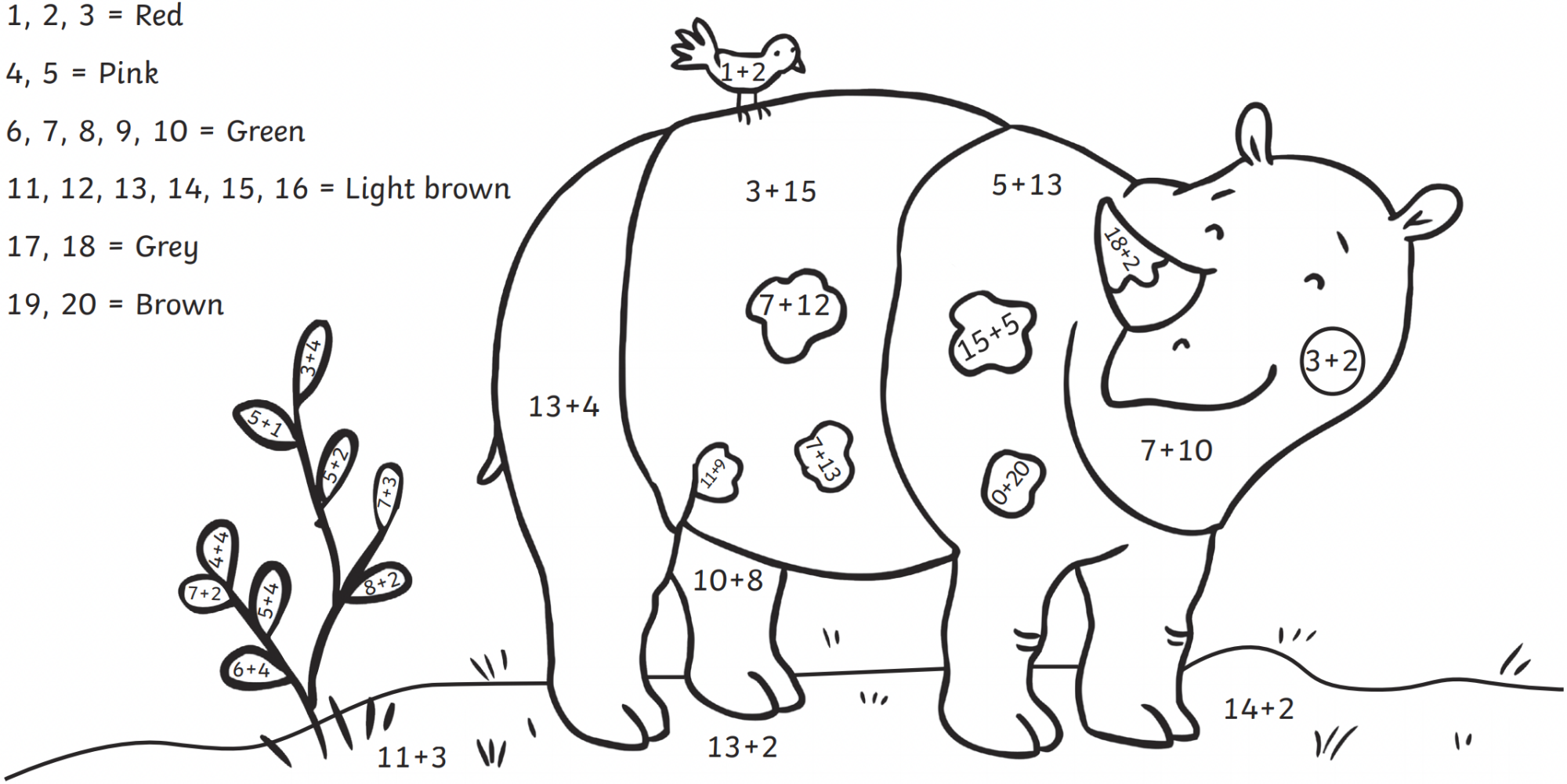

Solve the calculations to work out which colours to use.

1, 2, 3 = Red

4, 5 = Pink

6, 7, 8, 9, 10 = Green

11, 12, 13, 14, 15, 16 = Light brown

17, 18 = Grey

19, 20 = Brown

National Recycling Week Count and Graph

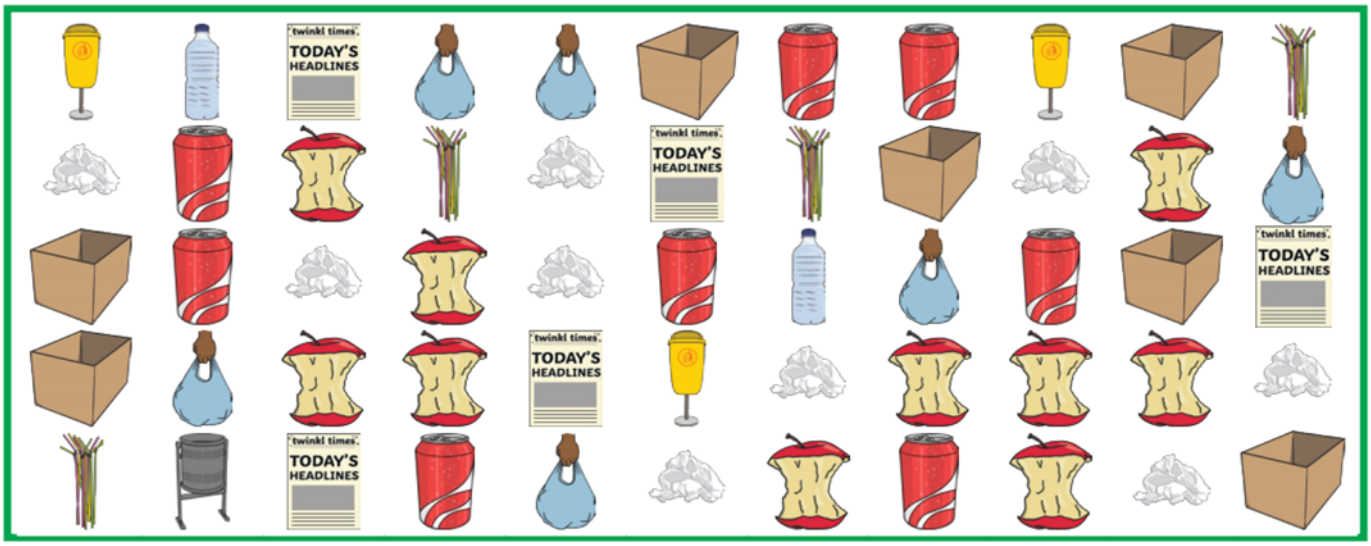

Count the objects and colour a box for each item.

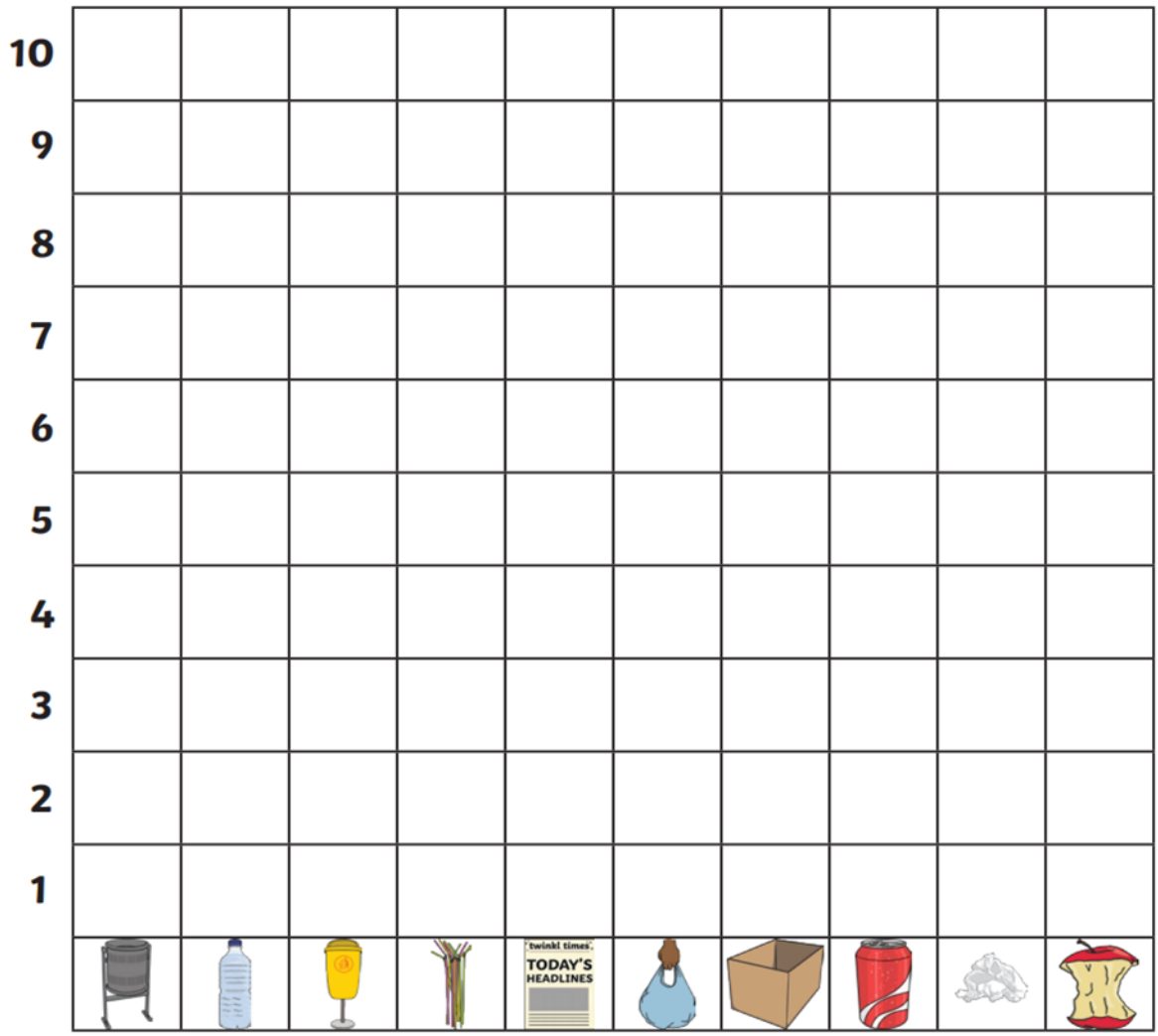

2D Shape Repeating Patterns

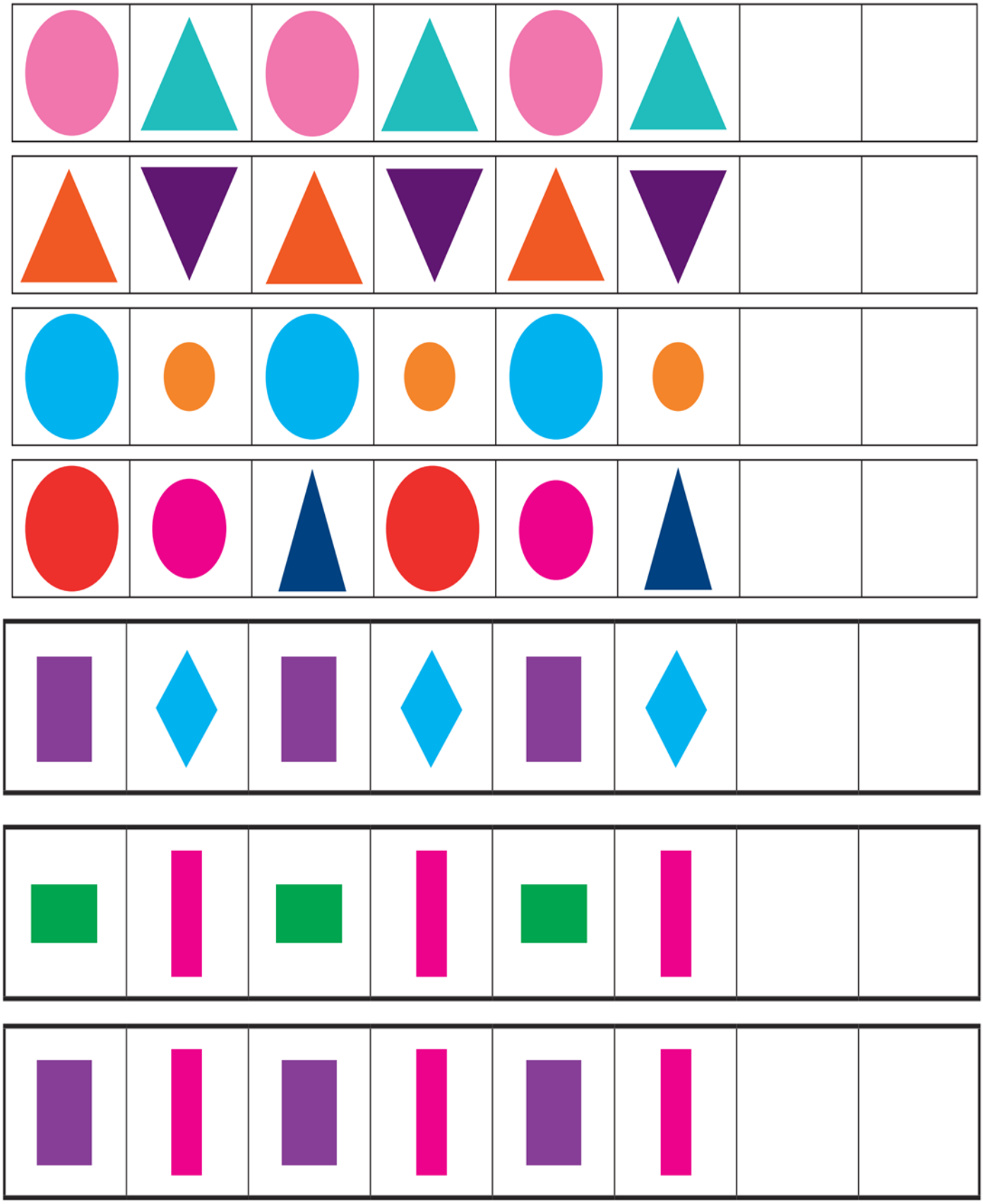

Can you complete the patterns? What shapes can you see?

Dinosaur Dot to Dot

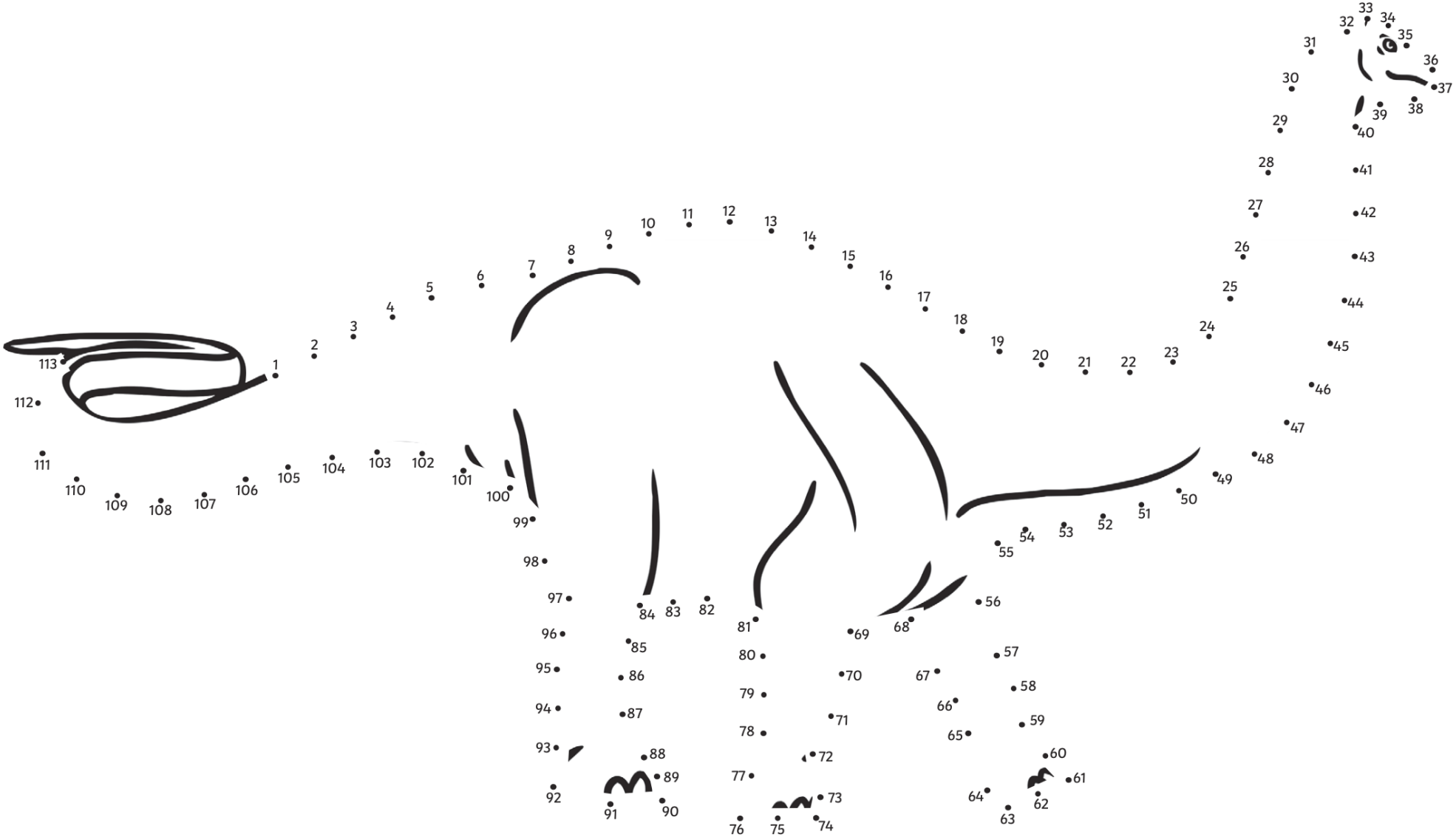